Strictly Confidential — (For Internal and Restricted Use Only)

Secondary School Certificate Examination

March 2017

Marking Scheme — Mathematics 30/1, 30/2, 30/3 [Outside Delhi]

General Instructions:

1. The Marking Scheme provides general guidelines to reduce subjectivity in the marking. The answers given in the Marking Scheme are suggested answers. The content is thus indicative. If a student has given any other answer which is different from the one given in the Marking Scheme, but conveys the meaning, such answers should be given full weightage

2. Evaluation is to be done as per instructions provided in the marking scheme. It should not be done according to one's own interpretation or any other consideration — Marking Scheme should be strictly adhered to and religiously followed.

3. Alternative methods are accepted. Proportional marks are to be awarded.

4. If a candidate has attempted an extra question, marks obtained in the question attempted first should be retained and the other answer should be scored out.

5. A full scale of marks - 0 to 90 has to be used. Please do not hesitate to award full marks if the answer deserves it.

6. Separate Marking Scheme for all the three sets has been given.

7. As per orders of the Hon'ble Supreme Court. The candidates would now be permitted to obtain photocopy of the Answer book on request on payment of the prescribed fee. All examiners/Head Examiners are once again reminded that they must ensure that evaluation is carried out strictly as per value points for each answer as given in the Marking Scheme.

Material Downloded From SUPERCOP

QUESTION PAPER CODE 30/1

EXPECTED ANSWER/VALUE POINTS

SECTION A

1. $a_{21} - a_7 = 84 \Rightarrow (a + 20d) - (a + 6d) = 84$ $\frac{1}{2}$

$\Rightarrow \quad 14d = 84$

$\Rightarrow \quad d = 6$ $\frac{1}{2}$

2.

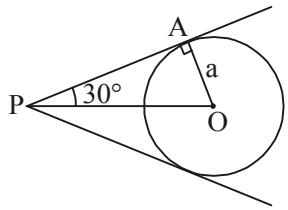

$\angle OPA = 30°$ $\frac{1}{2}$

$\sin 30° = \frac{a}{OP}$

$\Rightarrow \quad OP = 2a$ $\frac{1}{2}$

3.

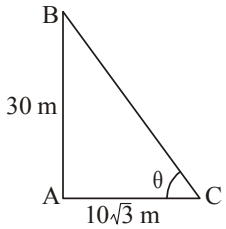

$\tan \theta = \frac{30}{10\sqrt{3}} = \sqrt{3}$ $\frac{1}{2}$

$\Rightarrow \quad \theta = 60°$ $\frac{1}{2}$

4. Let the number of rotten apples in the heap be n.

$\therefore \quad \frac{n}{900} = 0.18$ $\frac{1}{2}$

$\Rightarrow \quad n = 162$ $\frac{1}{2}$

SECTION B

5. Let the roots of the given equation be α and 6α. $\frac{1}{2}$

Thus the quadratic equation is $(x - \alpha)(x - 6\alpha) = 0$

Material Downloded From SUPERCOP

$\Rightarrow x^2 - 7\alpha x + 6\alpha^2 = 0$ ...(i) $\frac{1}{2}$

Given equation can be written as $x^2 - \frac{14}{p}x + \frac{8}{p} = 0$ ...(ii) $\frac{1}{2}$

Comparing the co-efficients in (i) & (ii) $7\alpha = \frac{14}{p}$ and $6\alpha^2 = \frac{8}{p}$

Solving to get $p = 3$ $\frac{1}{2}$

6. Here $d = \frac{-3}{4}$ $\frac{1}{2}$

Let the nth term be first negative term

$\therefore \quad 20 + (n-1)\left(\frac{-3}{4}\right) < 0$ $\frac{1}{2}$

$\Rightarrow \quad 3n > 83$

$\Rightarrow \quad n > 27\frac{2}{3}$ $\frac{1}{2}$

Hence 28th term is first negative term. $\frac{1}{2}$

7.

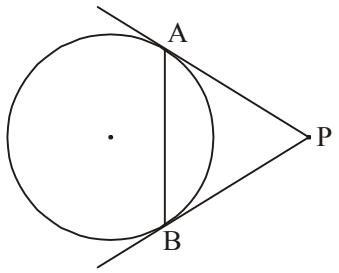

Case I:

Correct Figure $\frac{1}{2}$

Since PA = PB

Therefore in ΔPAB $\frac{1}{2}$

$\angle PAB = \angle PBA$ $\frac{1}{2}$

Case II: If the tangents at A and B are parallel then each angle between chord and tangent = 90° $\frac{1}{2}$

Material Downloded From SUPERCOP

8.

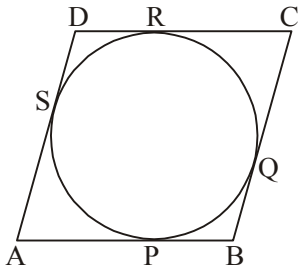

Here $AP = AS$

$BP = BQ$ 1

$CR = CQ$

$DR = DS$

Adding $(AP + PB) + (CR + RD) = (AS + SD) + (BQ + QC)$ $\frac{1}{2}$

$\Rightarrow \quad AB + CD = AD + BC$ $\frac{1}{2}$

9. Let the coordinates of points P and Q be (0, b) and (a, 0) resp. $\frac{1}{2}$

$\therefore \quad \frac{a}{2} = 2 \Rightarrow a = 4$ $\frac{1}{2}$

$\frac{b}{2} = -5 \Rightarrow b = -10$ $\frac{1}{2}$

$\therefore \quad P(0, -10)$ and $Q(4, 0)$ $\frac{1}{2}$

10. $PA^2 = PB^2$

$\Rightarrow \quad (x-5)^2 + (y-1)^2 = (x+1)^2 + (y-5)^2$ 1

$\Rightarrow \quad 12x = 8y$

$\Rightarrow \quad 3x = 2y$ 1

SECTION C

11. $D = 4(ac + bd)^2 - 4(a^2 + b^2)(c^2 + d^2)$ 1

$= -4(a^2d^2 + b^2c^2 - 2abcd)$

$= -4(ad - bc)^2$ 1

Since $ad \neq bc$

Therefore $D < 0$ $\frac{1}{2}$

The equation has no real roots $\frac{1}{2}$

Material Downloded From SUPERCOP

12. Here a = 5, l = 45 and S_n = 400

$\therefore \frac{n}{2}(a + l) = 400$ or $\frac{n}{2}(5 + 45) = 400$ 1

$\Rightarrow$ n = 16 $\frac{1}{2}$

Also 5 + 15d = 45 1

$\Rightarrow$ $d = \frac{8}{3}$ $\frac{1}{2}$

13.

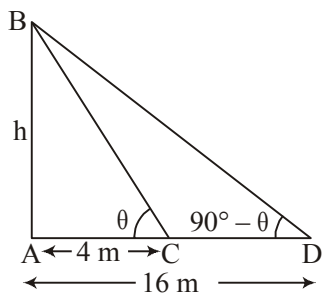

Correct Figure $\frac{1}{2}$

$\tan\theta = \frac{h}{4}$ ...(i) $\frac{1}{2}$

$\tan(90 - \theta) = \frac{h}{16}$

$\Rightarrow$ $\cot\theta = \frac{h}{16}$ ...(ii) 1

Solving (i) and (ii) to get

$h^2 = 64$

$\Rightarrow$ h = 8m 1

14. Let the number of black balls in the bag be n.

$\therefore$ Total number of balls are 15 + n 1

Prob(Black ball) = 3 × Prob(White ball)

$\Rightarrow$ $\frac{n}{15 + n} = 3 \times \frac{15}{15 + n}$ 1

$\Rightarrow$ n = 45 1

Material Downloded From SUPERCOP

15.

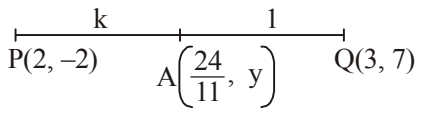

Let PA: AQ = k : 1

$\therefore \quad \dfrac{2+3k}{k+1} = \dfrac{24}{11}$ 1

$\Rightarrow \quad k = \dfrac{2}{9}$ $\frac{1}{2}$

Hence the ratio is 2 : 9. $\frac{1}{2}$

Therefore $y = \dfrac{-18+14}{11} = \dfrac{-4}{11}$ 1

16.

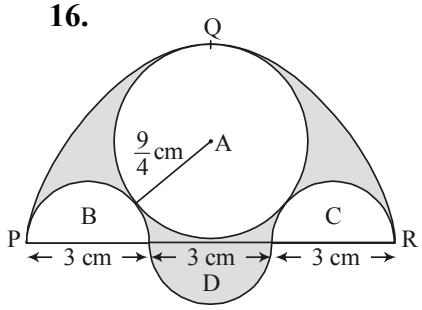

Area of semi-circle PQR $= \dfrac{\pi}{2}\left(\dfrac{9}{2}\right)^2 = \dfrac{81}{8}\pi \text{ cm}^2$ $\frac{1}{2}$

Area of region A $= \pi\left(\dfrac{9}{4}\right)^2 = \dfrac{81}{16}\pi \text{ cm}^2$ $\frac{1}{2}$

Area of region (B + C) $= \pi\left(\dfrac{3}{2}\right)^2 = \dfrac{9}{4}\pi \text{ cm}^2$ $\frac{1}{2}$

Area of region D $= \dfrac{\pi}{2}\left(\dfrac{3}{2}\right)^2 = \dfrac{9}{8}\pi \text{ cm}^2$ $\frac{1}{2}$

Area of shaded region $= \left(\dfrac{81}{8}\pi - \dfrac{81}{16}\pi - \dfrac{9}{4}\pi + \dfrac{9}{8}\pi\right)\text{cm}^2$

$= \dfrac{63}{16}\pi \text{ cm}^2$ or $\dfrac{99}{8}\text{cm}^2$ 1

17. Area of region ABDC $= \pi\dfrac{60}{360} \times (42^2 - 21^2)$

$= \dfrac{22}{7} \times \dfrac{1}{6} \times 63 \times 21$

$= 693 \text{ cm}^2$ 1

Area of shaded region $= \pi(42^2 - 21^2) -$ region ABDC

Material Downloded From SUPERCOP

$= \frac{22}{7} \times 63 \times 21 - 693$ 1

$= 4158 - 693$

$= 3465 \text{ cm}^2$ 1

18. Volume of water flowing in 40 min $= 5.4 \times 1.8 \times 25000 \times \frac{40}{60} \text{ m}^3$ 1

$= 162000 \text{ m}^3$ $\frac{1}{2}$

Height of standing water = 10 cm = 0.10 m

$\therefore$ Area to be irrigated $= \frac{162000}{0.10}$ 1

$= 1620000 \text{ m}^2$ $\frac{1}{2}$

19. Here $l = 4$ cm, $2\pi r_1 = 18$ cm and $2\pi r_2 = 6$ cm

$\Rightarrow$ $\pi r_1 = 9$, $\pi r_2 = 3$ 1

Curved surface area of frustum $= \pi(r_1 + r_2) \times l$ or $(\pi r_1 + \pi r_2) \times l$ 1

$= (9 + 3) \times 4$ $\frac{1}{2}$

$= 48 \text{ cm}^2$ $\frac{1}{2}$

20. Volume of cuboid $= 4.4 \times 2.6 \times 1 \text{ m}^3$ $\frac{1}{2}$

Inner and outer radii of cylindrical pipe = 30 cm, 35 cm $\frac{1}{2}$

$\therefore$ Volume of material used $= \frac{\pi}{100^2}(35^2 - 30^2) \times h \text{ m}^3$

$= \frac{\pi}{100^2} \times 65 \times 5h$ $\frac{1}{2}$

Material Downloded From SUPERCOP

Now $\frac{\pi}{100^2} \times 65 \times 5h = 4.4 \times 2.6$

$\Rightarrow \quad h = \frac{7 \times 4.4 \times 2.6 \times 100 \times 100}{22 \times 65 \times 5}$ $\frac{1}{2} + \frac{1}{2}$

$\Rightarrow \quad h = 112$ m $\frac{1}{2}$

SECTION D

21. Here $[(5x + 1) + (x + 1)3](x + 4) = 5(x + 1)(5x + 1)$ 1

$\Rightarrow \quad (8x + 4)(x + 4) = 5(5x^2 + 6x + 1)$

$\Rightarrow \quad 17x^2 - 6x - 11 = 0$ 1

$\Rightarrow \quad (17x + 11)(x - 1) = 0$ 1

$\Rightarrow \quad x = \frac{-11}{17}, x = 1$ 1

22. Let one tap fill the tank in x hrs.

Therefore, other tap fills the tank in $(x + 3)$ hrs. $\frac{1}{2}$

Work done by both the taps in one hour is

$\frac{1}{x} + \frac{1}{x+3} = \frac{13}{40}$ 1

$\Rightarrow \quad (2x + 3)\,40 = 13(x^2 + 3x)$

$\Rightarrow \quad 13x^2 - 41x - 120 = 0$ 1

$\Rightarrow (13x + 24)(x - 5) = 0$

$\Rightarrow \quad x = 5$ 1

(rejecting the negative value)

Hence one tap takes 5 hrs and another 8 hrs separately to fill the tank. $\frac{1}{2}$

Material Downloded From SUPERCOP

23. Let the first terms be a and a′ and d and d′ be their respective common differences.

$$\frac{S_n}{S'_n} = \frac{\frac{n}{2}(2a + (n-1)d)}{\frac{n}{2}(2a' + (n-1)d')} = \frac{7n+1}{4n+27}$$ 1

$$\Rightarrow \quad \frac{a + \left(\frac{n-1}{2}\right)d}{a' + \left(\frac{n-1}{2}\right)d'} = \frac{7n+1}{4n+27}$$ 1

To get ratio of 9th terms, replacing $\frac{n-1}{2} = 8$

$\Rightarrow \quad n = 17$ 1

Hence $\frac{t_9}{t'_9} = \frac{a+8d}{a'+8d'} = \frac{120}{95}$ or $\frac{24}{19}$ 1

24. Correct given, to prove, construction and figure $4 \times \frac{1}{2} = 2$

Correct Proof 2

25. In right angled ΔPOA and ΔOCA

$\Delta OPA \cong \Delta OCA$

$\therefore \quad \angle POA = \angle AOC \quad ...(i)$ 1

Also $\Delta OQB \cong \Delta OCB$

$\therefore \quad \angle QOB = \angle BOC \quad ...(ii)$ 1

Therefore $\angle AOB = \angle AOC + \angle COB$

$= \frac{1}{2}\angle POC + \frac{1}{2}\angle COQ$ 1

$= \frac{1}{2}(\angle POC + \angle COQ)$

$= \frac{1}{2} \times 180°$

$= 90°$ 1

Material Downloded From SUPERCOP

26. Correct construction of ΔABC and corresponding similar triangle 2+2

27.

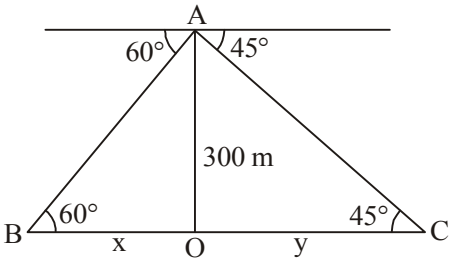

Correct Figure 1

$$\tan 45° = \frac{300}{y}$$

$$\Rightarrow \quad 1 = \frac{300}{y} \text{ or } y = 300$$ 1

$$\tan 60° = \frac{300}{x}$$

$$\Rightarrow \quad \sqrt{3} = \frac{300}{x} \text{ or } x = \frac{300}{\sqrt{3}} = 100\sqrt{3}$$ 1

Width of river $= 300 + 100\sqrt{3} = 300 + 173.2$

$= 473.2$ m 1

28. Points A, B and C are collinear

Therefore $\frac{1}{2}[(k+1)(2k+3-5k)+3k(5k-2k)+(5k-1)(2k-2k-3)] = 0$ 1

$= (k + 1)(3 - 3k) + 9k^2 - 3(5k - 1) = 0$

$= 2k^2 - 5k + 2 = 0$ 2

$= (k - 2)(2k - 1) = 0$

$\Rightarrow \quad k = 2, \frac{1}{2}$ 1

29. Total number of outcomes = 36 1

(i) P(even sum) $= \frac{18}{36} = \frac{1}{2}$ $1\frac{1}{2}$

(ii) P(even product) $= \frac{27}{36} = \frac{3}{4}$ $1\frac{1}{2}$

Material Downloded From SUPERCOP

30. Area of shaded region = $(21 \times 14) - \frac{1}{2} \times \pi \times 7 \times 7$ 1

$= 294 - \frac{1}{2} \times \frac{22}{7} \times 7 \times 7$

$= 294 - 77$

$= 217 \text{ cm}^2$. 1

Perimeter of shaded region = $21 + 14 + 21 + \frac{22}{7} \times 7$ 1

$= 56 + 22$

$= 78$ cm 1

31. Volume of rain water on the roof = Volume of cylindrical tank $\frac{1}{2}$

i.e., $22 \times 20 \times h = \frac{22}{7} \times 1 \times 1 \times 3.5$ 1

$\Rightarrow \quad h = \frac{1}{40}$ m 1

$= 2.5$ cm $\frac{1}{2}$

Water conservation must be encouraged

or views relevant to it. 1

Material Downloded From SUPERCOP

QUESTION PAPER CODE 30/2

EXPECTED ANSWER/VALUE POINTS

SECTION A

1.

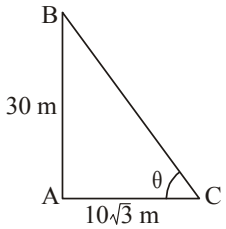

$\tan\theta = \dfrac{30}{10\sqrt{3}} = \sqrt{3}$ $\quad \dfrac{1}{2}$

$\Rightarrow \quad \theta = 60°$ $\quad \dfrac{1}{2}$

2. Let the number of rotten apples in the heap be n.

$\therefore \quad \dfrac{n}{900} = 0.18$ $\quad \dfrac{1}{2}$

$\Rightarrow \quad n = 162$ $\quad \dfrac{1}{2}$

3. $a_{21} - a_7 = 84 \Rightarrow (a + 20d) - (a + 6d) = 84$ $\quad \dfrac{1}{2}$

$\Rightarrow \quad 14d = 84$

$\Rightarrow \quad d = 6$ $\quad \dfrac{1}{2}$

4.

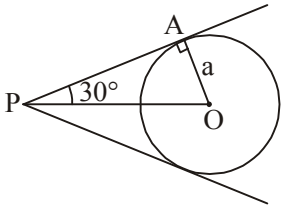

$\angle OPA = 30°$ $\quad \dfrac{1}{2}$

$\sin 30° = \dfrac{a}{OP}$

$\Rightarrow \quad OP = 2a$ $\quad \dfrac{1}{2}$

SECTION B

5. Let the coordinates of points P and Q be (0, b) and (a, 0) resp. $\quad \dfrac{1}{2}$

$\therefore \quad \dfrac{a}{2} = 2 \Rightarrow a = 4$ $\quad \dfrac{1}{2}$

Material Downloded From SUPERCOP

$\frac{b}{2} = -5 \Rightarrow b = -10$ $\frac{1}{2}$

$\therefore$ P(0, –10) and Q(4, 0) $\frac{1}{2}$

6. $PA^2 = PB^2$

$\Rightarrow (x-5)^2 + (y-1)^2 = (x+1)^2 + (y-5)^2$ 1

$\Rightarrow 12x = 8y$

$\Rightarrow 3x = 2y$ 1

7. Let the roots of the given equation be α and 6α. $\frac{1}{2}$

Thus the quadratic equation is $(x-\alpha)(x-6\alpha) = 0$

$\Rightarrow x^2 - 7\alpha x + 6\alpha^2 = 0$ ...(i) $\frac{1}{2}$

Given equation can be written as $x^2 - \frac{14}{p}x + \frac{8}{p} = 0$ ...(ii) $\frac{1}{2}$

Comparing the co-efficients in (i) & (ii) $7\alpha = \frac{14}{p}$ and $6\alpha^2 = \frac{8}{p}$

Solving to get p = 3 $\frac{1}{2}$

8.

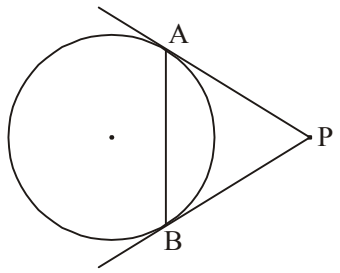

Case I:

Correct Figure $\frac{1}{2}$

Since PA = PB

Therefore in ΔPAB $\frac{1}{2}$

$\angle PAB = \angle PBA$ $\frac{1}{2}$

Case II: If the tangents at A and B are parallel then each angle between chord and tangent = 90° $\frac{1}{2}$

Material Downloded From SUPERCOP

9.

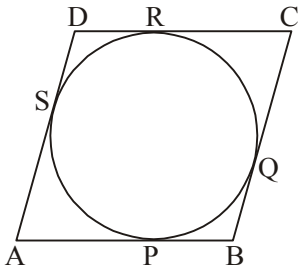

Here $AP = AS$

$BP = BQ$ 1

$CR = CQ$

$DR = DS$

Adding $(AP + PB) + (CR + RD) = (AS + SD) + (BQ + QC)$ $\frac{1}{2}$

$\Rightarrow \quad AB + CD = AD + BC$ $\frac{1}{2}$

10. Here $a = 8$, $d = 6$

Let $a_n = 72 + a_{41}$

$\Rightarrow \quad 8 + (n - 1)6 = 72 + 8 + 40 \times 6$ 1

$\Rightarrow \quad 6n = 318$

$\Rightarrow \quad n = 53.$ 1

SECTION C

11. Volume of cuboid $= 4.4 \times 2.6 \times 1\ m^3$ $\frac{1}{2}$

Inner and outer radii of cylindrical pipe = 30 cm, 35 cm $\frac{1}{2}$

$\therefore$ Volume of material used $= \frac{\pi}{100^2}(35^2 - 30^2) \times h\ m^3$

$= \frac{\pi}{100^2} \times 65 \times 5h$ $\frac{1}{2}$

Now $\frac{\pi}{100^2} \times 65 \times 5h = 4.4 \times 2.6$

$\Rightarrow \quad h = \frac{7 \times 4.4 \times 2.6 \times 100 \times 100}{22 \times 65 \times 5}$ $\frac{1}{2} + \frac{1}{2}$

$\Rightarrow \quad h = 112\ m$ $\frac{1}{2}$

Material Downloded From SUPERCOP

12. Area of region ABDC $= \pi \frac{60}{360} \times (42^2 - 21^2)$

$= \frac{22}{7} \times \frac{1}{6} \times 63 \times 21$

$= 693 \text{ cm}^2$ 1

Area of shaded region $= \pi(42^2 - 21^2) -$ region ABDC

$= \frac{22}{7} \times 63 \times 21 - 693$ 1

$= 4158 - 693$

$= 3465 \text{ cm}^2$ 1

13. Volume of water flowing in 40 min $= 5.4 \times 1.8 \times 25000 \times \frac{40}{60} \text{ m}^3$ 1

$= 162000 \text{ m}^3$ $\frac{1}{2}$

Height of standing water = 10 cm = 0.10 m

$\therefore$ Area to be irrigated $= \frac{162000}{0.10}$ 1

$= 1620000 \text{ m}^2$ $\frac{1}{2}$

14.

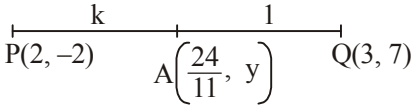

Let PA: AQ = k : 1

$\therefore \quad \frac{2+3k}{k+1} = \frac{24}{11}$ 1

$\Rightarrow \quad k = \frac{2}{9}$ $\frac{1}{2}$

Hence the ratio is 2 : 9. $\frac{1}{2}$

Therefore $y = \frac{-18+14}{11} = \frac{-4}{11}$ 1

Material Downloded From SUPERCOP

15.

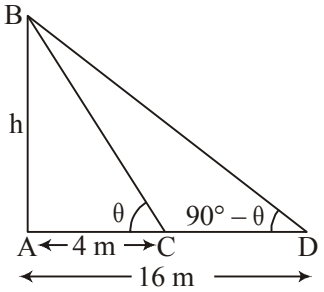

Correct Figure $\frac{1}{2}$

$\tan\theta = \frac{h}{4}$ ...(i) $\frac{1}{2}$

$\tan(90-\theta) = \frac{h}{16}$

$\Rightarrow \quad \cot\theta = \frac{h}{16}$ ...(ii) 1

Solving (i) and (ii) to get

$h^2 = 64$

$\Rightarrow \quad h = 8\text{m}$ 1

16. Let the number of black balls in the bag be n.

$\therefore$ Total number of balls are $15 + n$ 1

Prob(Black ball) = 3 × Prob(White ball)

$\Rightarrow \quad \frac{n}{15+n} = 3 \times \frac{15}{15+n}$ 1

$\Rightarrow \quad n = 45$ 1

17.

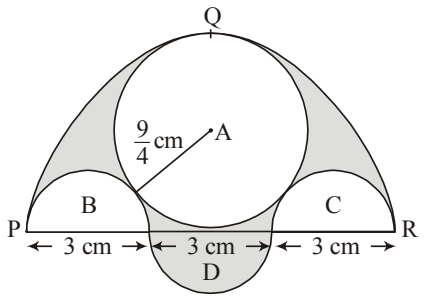

Area of semi-circle PQR $= \frac{\pi}{2}\left(\frac{9}{2}\right)^2 = \frac{81}{8}\pi\ \text{cm}^2$ $\frac{1}{2}$

Area of region A $= \pi\left(\frac{9}{4}\right)^2 = \frac{81}{16}\pi\ \text{cm}^2$ $\frac{1}{2}$

Area of region (B + C) $= \pi\left(\frac{3}{2}\right)^2 = \frac{9}{4}\pi\ \text{cm}^2$ $\frac{1}{2}$

Area of region D $= \frac{\pi}{2}\left(\frac{3}{2}\right)^2 = \frac{9}{8}\pi\ \text{cm}^2$ $\frac{1}{2}$

Area of shaded region $= \left(\frac{81}{8}\pi - \frac{81}{16}\pi - \frac{9}{4}\pi + \frac{9}{8}\pi\right)\text{cm}^2$

$= \frac{63}{16}\pi\ \text{cm}^2$ or $\frac{99}{8}\text{cm}^2$ 1

Material Downloded From SUPERCOP

18.

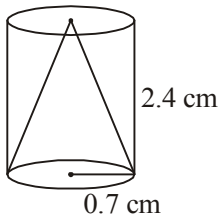

Total surface area of remaining soild

$= \pi r l + \pi r^2 + 2\pi rh$ 1

$l = \sqrt{(2.4)^2 + (0.7)^2} = 2.5$ cm $\frac{1}{2}$

$\therefore$ TSA $= \pi r(l + r + 2h)$

$= \frac{22}{7} \times 0.7(2.5 + 0.7 + 4.8)$

$= 17.6$ cm^2 $1\frac{1}{2}$

19. Here $a_{10} = 52$

$\Rightarrow$ $a + 9d = 52$ ...(i) 1

Also $a_{17} = 20 + a_{13}$

$\Rightarrow$ $a + 16d = 20 + a + 12d$

$\Rightarrow$ $4d = 20$ ...(ii) 1

Solving to get $d = 5$ and $a = 7$ $\frac{1}{2} + \frac{1}{2}$

or A.P. is 7, 12, 17, 22, ...

20. For equal roots $D = 0$

Therefore $4(a^2 - bc)^2 - 4(c^2 - ab)(b^2 - ac) = 0$ 1

$4[a^4 + b^2c^2 - 2a^2bc - b^2c^2 + ac^3 + ab^3 - a^2bc] = 0$ 1

$\Rightarrow$ $a(a^3 + b^3 + c^3 - 3abc) = 0$ $\frac{1}{2}$

$\Rightarrow$ $a = 0$ or $a^3 + b^3 + c^3 = 3abc$ $\frac{1}{2}$

Material Downloded From SUPERCOP

SECTION D

21. Points A, B and C are collinear

Therefore $\frac{1}{2}[(k+1)(2k+3-5k)+3k(5k-2k)+(5k-1)(2k-2k-3)]=0$ 1

$= (k + 1)(3 - 3k) + 9k^2 - 3(5k - 1) = 0$

$= 2k^2 - 5k + 2 = 0$ 2

$= (k - 2)(2k - 1) = 0$

$\Rightarrow \quad k = 2, \frac{1}{2}$ 1

22. Total number of outcomes = 36 1

(i) P(even sum) = $\frac{18}{36} = \frac{1}{2}$ $1\frac{1}{2}$

(ii) P(even product) = $\frac{27}{36} = \frac{3}{4}$ $1\frac{1}{2}$

23. Correct construction of ΔABC and corresponding similar triangle 2+2

24. Volume of rain water on the roof = Volume of cylindrical tank $\frac{1}{2}$

i.e., $22 \times 20 \times h = \frac{22}{7} \times 1 \times 1 \times 3.5$ 1

$\Rightarrow \quad h = \frac{1}{40}$ m 1

$= 2.5$ cm $\frac{1}{2}$

Water conservation must be encouraged

or views relevant to it. 1

25. Correct given, to prove, construction and figure $4 \times \frac{1}{2} = 2$

Correct Proof 2

Material Downloded From SUPERCOP

26. In right angled ΔPOA and ΔOCA

$\Delta OPA \cong \Delta OCA$

$\therefore \quad \angle POA = \angle AOC \quad ...(i)$ 1

Also $\Delta OQB \cong \Delta OCB$

$\therefore \quad \angle QOB = \angle BOC \quad ...(ii)$ 1

Therefore $\angle AOB = \angle AOC + \angle COB$

$= \frac{1}{2}\angle POC + \frac{1}{2}\angle COQ$ 1

$= \frac{1}{2}(\angle POC + \angle COQ)$

$= \frac{1}{2} \times 180°$

$= 90°$ 1

27. Let the first terms be a and a′ and d and d′ be their respective common differences.

$$\frac{S_n}{S'_n} = \frac{\frac{n}{2}(2a + (n-1)d)}{\frac{n}{2}(2a' + (n-1)d')} = \frac{7n+1}{4n+27}$$ 1

$$\Rightarrow \quad \frac{a + \left(\frac{n-1}{2}\right)d}{a' + \left(\frac{n-1}{2}\right)d'} = \frac{7n+1}{4n+27}$$ 1

To get ratio of 9th terms, replacing $\frac{n-1}{2} = 8$

$\Rightarrow \quad n = 17$ 1

Hence $\frac{t_9}{t'_9} = \frac{a+8d}{a'+8d'} = \frac{120}{95}$ or $\frac{24}{19}$ 1

28. $[(x-5) + (2x+3)]9 = 10(2x-3)(x-5)$ 1

$\Rightarrow \quad 20x^2 - 157x + 222 = 0$ 1

Material Downloded From SUPERCOP

$\Rightarrow \quad (x-6)(20x-37)=0$ 1

$\Rightarrow \quad x = 6, \dfrac{37}{20}$ 1

29. Let original speed of train be x km/hr

Therefore $\dfrac{300}{x} - \dfrac{300}{x+5} = 2$ $1\dfrac{1}{2}$

$\Rightarrow \quad x^2 + 5x - 750 = 0$ 1

$\Rightarrow \quad (x+30)(x-25) = 0$

$\Rightarrow \quad x = 25$ or $x = -30$ 1

$\therefore \quad$ Speed = 25 km/hr $\dfrac{1}{2}$

30.

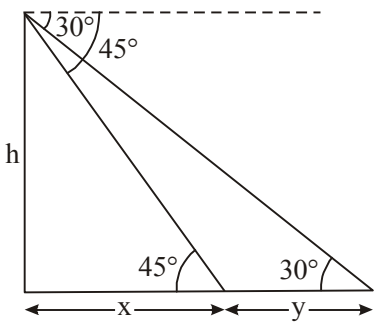

Correct Figure 1

$\dfrac{h}{x} = \tan 45° = 1$

$\Rightarrow \quad h = x \quad ...(i)$ $\dfrac{1}{2}$

$\dfrac{h}{x+y} = \tan 30° = \dfrac{1}{\sqrt{3}}$

$\Rightarrow \quad \sqrt{3}h = x + y \quad ...(ii)$ $\dfrac{1}{2}$

Therefore from (i) & (ii) $\sqrt{3}x = x + y$

$\Rightarrow \quad y = x(\sqrt{3}-1)$ 1

To cover a distance of $x(\sqrt{3}-1)$, car takes 12 min.

$\therefore$ Time taken by car to cover a distance of x units $= \dfrac{12}{\sqrt{3}-1}$ minutes

$= \quad 6(\sqrt{3}+1)$ min 1

or 16.4 min (approx).

Material Downloded From SUPERCOP

31.

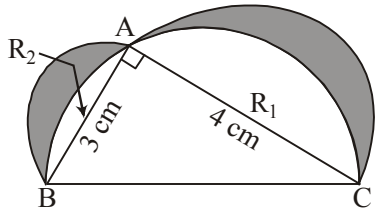

$$BC = \sqrt{3^2 + 4^2} = 5 \text{ cm} \qquad \frac{1}{2}$$

$$\text{Area } (R_1 + R_2) = \frac{\pi}{2}\left(\frac{5}{2}\right)^2 - \frac{1}{2} \times 3 \times 4 \text{ cm}^2$$

$$= \left(\frac{25}{8}\pi - 6\right) \text{cm}^2 \qquad ...(i) \qquad 1$$

$$\text{Area of shaded region} = \frac{\pi}{2}\left(\frac{3}{2}\right)^2 + \frac{\pi}{2}(2)^2 - \left[\frac{25}{8}\pi - 6\right] \text{cm}^2 \qquad 1$$

$$= \frac{\pi}{2}\left(\frac{9}{4} + 4 - \frac{25}{4}\right) + 6 \qquad 1$$

$$= 6 \text{ cm}^2 \qquad \frac{1}{2}$$

Material Downloded From SUPERCOP

QUESTION PAPER CODE 30/3

EXPECTED ANSWER/VALUE POINTS

SECTION A

1. Let the number of rotten apples in the heap be n.

$\therefore \quad \frac{n}{900} = 0.18$ $\quad \frac{1}{2}$

$\Rightarrow \quad n = 162$ $\quad \frac{1}{2}$

2.

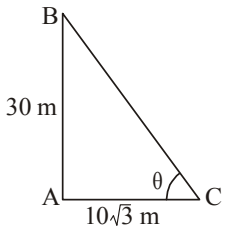

$\tan\theta = \frac{30}{10\sqrt{3}} = \sqrt{3}$ $\quad \frac{1}{2}$

$\Rightarrow \quad \theta = 60°$ $\quad \frac{1}{2}$

3.

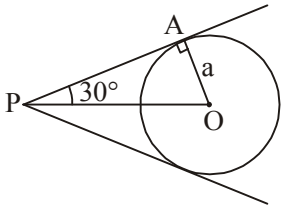

$\angle OPA = 30°$ $\quad \frac{1}{2}$

$\sin 30° = \frac{a}{OP}$

$\Rightarrow \quad OP = 2a$ $\quad \frac{1}{2}$

4. $a_{21} - a_7 = 84 \Rightarrow (a + 20d) - (a + 6d) = 84$ $\quad \frac{1}{2}$

$\Rightarrow \quad 14d = 84$

$\Rightarrow \quad d = 6$ $\quad \frac{1}{2}$

Material Downloded From SUPERCOP

SECTION B

5.

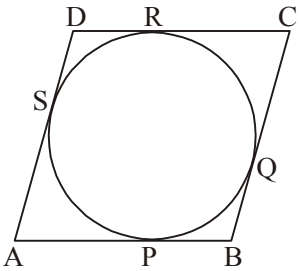

Here AP = AS

BP = BQ 1

CR = CQ

DR = DS

Adding (AP + PB) + (CR + RD) = (AS + SD) + (BQ + QC) $\frac{1}{2}$

$\Rightarrow$ AB + CD = AD + BC $\frac{1}{2}$

6.

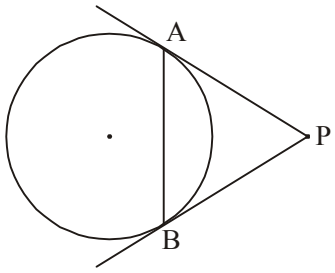

Case I:

Correct Figure $\frac{1}{2}$

Since PA = PB

Therefore in ΔPAB $\frac{1}{2}$

$\angle$PAB = $\angle$PBA $\frac{1}{2}$

Case II: If the tangents at A and B are parallel then each angle between chord and tangent = 90° $\frac{1}{2}$

7. Let the coordinates of points P and Q be (0, b) and (a, 0) resp. $\frac{1}{2}$

$\therefore \quad \frac{a}{2} = 2 \Rightarrow a = 4$ $\frac{1}{2}$

$\frac{b}{2} = -5 \Rightarrow b = -10$ $\frac{1}{2}$

$\therefore$ P(0, –10) and Q(4, 0) $\frac{1}{2}$

8. $PA^2 = PB^2$

$\Rightarrow \quad (x-5)^2 + (y-1)^2 = (x+1)^2 + (y-5)^2$ 1

$\Rightarrow \quad 12x = 8y$

$\Rightarrow \quad 3x = 2y$ 1

Material Downloded From SUPERCOP

9. Let the roots of the given equation be α and 6α. $\frac{1}{2}$

Thus the quadratic equation is $(x-\alpha)(x-6\alpha)=0$

$\Rightarrow x^2 - 7\alpha x + 6\alpha^2 = 0$ ...(i) $\frac{1}{2}$

Given equation can be written as $x^2 - \frac{14}{p}x + \frac{8}{p} = 0$ ...(ii) $\frac{1}{2}$

Comparing the co-efficients in (i) & (ii) $7\alpha = \frac{14}{p}$ and $6\alpha^2 = \frac{8}{p}$

Solving to get $p = 3$ $\frac{1}{2}$

10. Here $a_n = a'_n$

$\Rightarrow$ $63 + (n-1)2 = 3 + (n-1)7$ 1

$\Rightarrow$ $5n = 65$

$\Rightarrow$ $n = 13.$ 1

SECTION C

11.

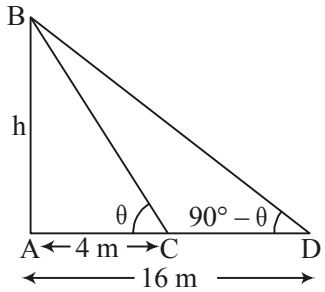

Correct Figure $\frac{1}{2}$

$\tan\theta = \frac{h}{4}$ ...(i) $\frac{1}{2}$

$\tan(90-\theta) = \frac{h}{16}$

$\Rightarrow$ $\cot\theta = \frac{h}{16}$ ...(ii) 1

Solving (i) and (ii) to get

$h^2 = 64$

$\Rightarrow$ $h = 8m$ 1

Material Downloded From SUPERCOP

12. Let the number of black balls in the bag be n.

$\therefore$ Total number of balls are $15 + n$ 1

Prob(Black ball) = 3 × Prob(White ball)

$\Rightarrow \quad \dfrac{n}{15+n} = 3 \times \dfrac{15}{15+n}$ 1

$\Rightarrow \quad n = 45$ 1

13.

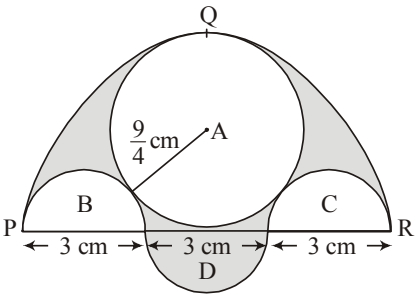

Area of semi-circle PQR $= \dfrac{\pi}{2}\left(\dfrac{9}{2}\right)^2 = \dfrac{81}{8}\pi \text{ cm}^2$ $\frac{1}{2}$

Area of region A $= \pi\left(\dfrac{9}{4}\right)^2 = \dfrac{81}{16}\pi \text{ cm}^2$ $\frac{1}{2}$

Area of region (B + C) $= \pi\left(\dfrac{3}{2}\right)^2 = \dfrac{9}{4}\pi \text{ cm}^2$ $\frac{1}{2}$

Area of region D $= \dfrac{\pi}{2}\left(\dfrac{3}{2}\right)^2 = \dfrac{9}{8}\pi \text{ cm}^2$ $\frac{1}{2}$

Area of shaded region $= \left(\dfrac{81}{8}\pi - \dfrac{81}{16}\pi - \dfrac{9}{4}\pi + \dfrac{9}{8}\pi\right)\text{cm}^2$

$= \dfrac{63}{16}\pi \text{ cm}^2$ or $\dfrac{99}{8}\text{cm}^2$ 1

14.

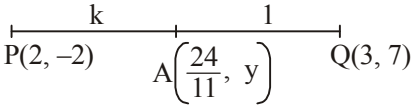

Let PA: AQ = k : 1

$\therefore \quad \dfrac{2+3k}{k+1} = \dfrac{24}{11}$ 1

$\Rightarrow \quad k = \dfrac{2}{9}$ $\frac{1}{2}$

Hence the ratio is 2 : 9. $\frac{1}{2}$

Therefore $y = \dfrac{-18+14}{11} = \dfrac{-4}{11}$ 1

Material Downloded From SUPERCOP

15. Volume of water flowing in 40 min $= 5.4 \times 1.8 \times 25000 \times \frac{40}{60}\ m^3$ 1

$= 162000\ m^3$ $\frac{1}{2}$

Height of standing water = 10 cm = 0.10 m

$\therefore$ Area to be irrigated $= \frac{162000}{0.10}$ 1

$= 1620000\ m^2$ $\frac{1}{2}$

16. Area of region ABDC $= \pi \frac{60}{360} \times (42^2 - 21^2)$

$= \frac{22}{7} \times \frac{1}{6} \times 63 \times 21$

$= 693\ cm^2$ 1

Area of shaded region $= \pi(42^2 - 21^2) -$ region ABDC

$= \frac{22}{7} \times 63 \times 21 - 693$ 1

$= 4158 - 693$

$= 3465\ cm^2$ 1

17. Volume of cuboid $= 4.4 \times 2.6 \times 1\ m^3$ $\frac{1}{2}$

Inner and outer radii of cylindrical pipe = 30 cm, 35 cm $\frac{1}{2}$

$\therefore$ Volume of material used $= \frac{\pi}{100^2}(35^2 - 30^2) \times h\ m^3$

$= \frac{\pi}{100^2} \times 65 \times 5h$ $\frac{1}{2}$

Now $\frac{\pi}{100^2} \times 65 \times 5h = 4.4 \times 2.6$

Material Downloded From SUPERCOP

$\Rightarrow \quad h = \dfrac{7 \times 4.4 \times 2.6 \times 100 \times 100}{22 \times 65 \times 5}$ $\quad \frac{1}{2} + \frac{1}{2}$

$\Rightarrow \quad h = 112$ m $\quad \frac{1}{2}$

18.

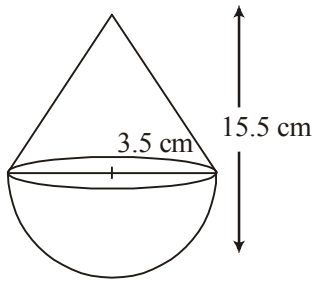

Height of cone = 15.5 – 3.5 = 12 cm $\quad \frac{1}{2}$

$\therefore \quad l = \sqrt{(3.5)^2 + 12^2} = 12.5$ cm $\quad 1$

Total surface area = $\pi rl + 2\pi r^2$

$= \dfrac{22}{7} \times 3.5\,(12.5 + 7)$ $\quad 1$

$= 214.5$ cm^2 $\quad \frac{1}{2}$

19. Here a = 9, d = 8, Sn = 636

Therefore $636 = \dfrac{n}{2}[18 + (n-1)8]$ $\quad 1$

$\Rightarrow \quad 4n^2 + 5n - 636 = 0$ $\quad 1$

$\Rightarrow \quad (4n + 53)(n - 12) = 0$

$n = 12$ $\quad 1$

20. For equal roots D = 0

$\Rightarrow \quad 4(ac + bd)^2 - 4(a^2 + b^2)(c^2 + d^2) = 0$ $\quad 1$

$\Rightarrow \quad 4(a^2c^2 + b^2d^2 + 2abcd - a^2c^2 - a^2d^2 - b^2c^2 - b^2d^2) = 0$

$\Rightarrow \quad -4(a^2d^2 + b^2c^2 - 2abcd) = 0$ $\quad 1$

$\Rightarrow \quad (ad - bc)^2 = 0$ $\quad \frac{1}{2}$

$\Rightarrow \quad ad = bc$

$\Rightarrow \quad \dfrac{a}{b} = \dfrac{c}{d}$ $\quad \frac{1}{2}$

Material Downloded From SUPERCOP

SECTION D

21. Points A, B and C are collinear

Therefore $\frac{1}{2}[(k+1)(2k+3-5k)+3k(5k-2k)+(5k-1)(2k-2k-3)]=0$ 1

$= (k + 1)(3 - 3k) + 9k^2 - 3(5k - 1) = 0$

$= 2k^2 - 5k + 2 = 0$ 2

$= (k - 2)(2k - 1) = 0$

$\Rightarrow \quad k = 2, \frac{1}{2}$ 1

22. Correct construction of ΔABC and corresponding similar triangle 2+2

23. Total number of outcomes = 36 1

(i) P(even sum) = $\frac{18}{36} = \frac{1}{2}$ $1\frac{1}{2}$

(ii) P(even product) = $\frac{27}{36} = \frac{3}{4}$ $1\frac{1}{2}$

24. In right angled ΔPOA and ΔOCA

$\Delta OPA \cong \Delta OCA$

$\therefore \quad \angle POA = \angle AOC \quad ...(i)$ 1

Also $\Delta OQB \cong \Delta OCB$

$\therefore \quad \angle QOB = \angle BOC \quad ...(ii)$ 1

Therefore $\angle AOB = \angle AOC + \angle COB$

$= \frac{1}{2}\angle POC + \frac{1}{2}\angle COQ$ 1

$= \frac{1}{2}(\angle POC + \angle COQ)$

$= \frac{1}{2} \times 180°$

$= 90°$ 1

Material Downloded From SUPERCOP

25. Volume of rain water on the roof = Volume of cylindrical tank $\frac{1}{2}$

i.e., $22 \times 20 \times h = \frac{22}{7} \times 1 \times 1 \times 3.5$ 1

$\Rightarrow \quad h = \frac{1}{40} m$ 1

$= 2.5$ cm $\frac{1}{2}$

Water conservation must be encouraged

or views relevant to it. 1

26. Correct given, to prove, construction and figure $4 \times \frac{1}{2} = 2$

Correct Proof 2

27. Let the first terms be a and a′ and d and d′ be their respective common differences.

$$\frac{S_n}{S'_n} = \frac{\frac{n}{2}(2a + (n-1)d)}{\frac{n}{2}(2a' + (n-1)d')} = \frac{7n+1}{4n+27}$$ 1

$$\Rightarrow \quad \frac{a + \left(\frac{n-1}{2}\right)d}{a' + \left(\frac{n-1}{2}\right)d'} = \frac{7n+1}{4n+27}$$ 1

To get ratio of 9th terms, replacing $\frac{n-1}{2} = 8$

$\Rightarrow \quad n = 17$ 1

Hence $\frac{t_9}{t'_9} = \frac{a+8d}{a'+8d'} = \frac{120}{95}$ or $\frac{24}{19}$ 1

28. $(x-1)^2 + (2x+1)^2 = 2(2x+1)(x-1)$ 1

$\Rightarrow \quad x^2 + 1 - 2x + 4x^2 + 1 + 4x = 4x^2 - 4x + 2x - 2$ 1

Material Downloded From SUPERCOP

$\Rightarrow \quad x^2 + 4x + 4 = 0$ $\frac{1}{2}$

$\Rightarrow \quad (x + 2)^2 = 0$ 1

$\Rightarrow \quad x = -2$ $\frac{1}{2}$

29. Let B take x days to finish the work.

Therefore number of days taken by A = x – 6 $\frac{1}{2}$

Work done by both in one day is

$$\frac{1}{x} + \frac{1}{x-6} = \frac{1}{4}$$ 1

$\Rightarrow \quad x^2 - 14x + 24 = 0$ 1

$\Rightarrow \quad (x - 12)(x - 2) = 0$

$\Rightarrow \quad x = 12$ or $x = 2$ 1

$x \neq 2 \quad \therefore$ B takes 12 days to complete the work $\frac{1}{2}$

30.

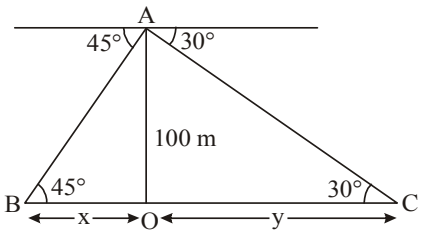

Correct Figure 1

$$\frac{100}{x} = \tan 45° = 1$$

$\Rightarrow \quad x = 100 \quad ...(i)$ $\frac{1}{2}$

$$\frac{100}{y} = \tan 30° = \frac{1}{\sqrt{3}}$$

$\Rightarrow \quad y = 100\sqrt{3} \quad ...(ii)$ 1

Distance between the cars = $x + y = 100(\sqrt{3} + 1)$ 1

$= 273.2$ m $\frac{1}{2}$

Material Downloded From SUPERCOP

31.

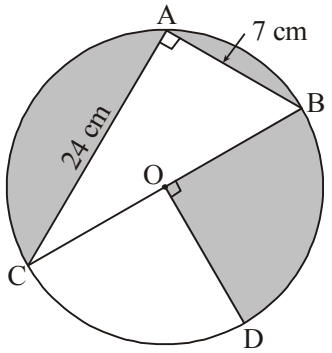

Diameter BC $= \sqrt{24^2 + 7^2} = 25$ cm $\quad \frac{1}{2}$

Area $\Delta CAB = \frac{1}{2} \times 24 \times 7 = 84 \text{ cm}^2$ $\quad 1$

Area of shaded region $= \frac{\pi}{2}\left(\frac{25}{2}\right)^2 - 84 + \frac{\pi}{4}\left(\frac{25}{2}\right)^2$ $\quad 1$

$= \left(\frac{1875\pi}{16} - 84\right) \text{cm}^2$ $\quad 1$

$= (117.18\pi - 84) \text{ cm}^2$ $\quad \frac{1}{2}$

or $\quad = 283.94 \text{ cm}^2$

Material Downloded From SUPERCOP