HINTS & SOLUTIONS
for
CBSE Preliminary 2011

1. The dimensions of $(\mu_0\varepsilon_0)^{-\frac{1}{2}}$ are

(1) $\left[L^{-\frac{1}{2}}\,T^{\frac{1}{2}}\right]$ (2) $\left[L^{\frac{1}{2}}\,T^{-\frac{1}{2}}\right]$

(3) $[L^{-1}T]$ (4) $[LT^{-1}]$

Sol. Answer (4)

Given expression is that of speed of light.

2. The moment of inertia of a thin uniform rod of mass M and length L about an axis passing through its midpoint and perpendicular to its length is I_0. Its moment of inertia about an axis passing through one of its ends and perpendicular to its length is

(1) $I_0 + ML^2$ (2) $I_0 + \frac{ML^2}{2}$

(3) $I_0 + \frac{ML^2}{4}$ (4) $I_0 + 2ML^2$

Sol. Answer (3)

$I = I_{CM} + Mh^2$

(Parallel axis theorem)

3. A boy standing at the top of a tower of 20 m height drops a stone. Assuming g = 10 ms^{-2}, the velocity with which it hits the ground is

(1) 5.0 m/s (2) 10.0 m/s

(3) 20.0 m/s (4) 40.0 m/s

Sol. Answer (3)

$v = \sqrt{2gh} = \sqrt{2 \times 10 \times 20}$ = 20 m/s

4. A person of mass 60 kg is inside a lift of mass 940 kg and presses the button one control panel. The lift starts moving upwards with an acceleration 1.0 m/s^2. If $g = 10$ ms^{-2}, the tension in the supporting cable is

(1) 1200 N (2) 8600 N

(3) 9680 N (4) 11000 N

Sol. Answer (4)

$T = (M + m)\ (g + a) = (940 + 60)\ (10 + 1) = 11000$ N

5. A body projected vertically from the earth reaches a height equal to earth's radius before returning to the earth. The power exerted by the gravitational force is greatest

(1) At the instant just after the body is projected

(2) At the highest position of the body

(3) At the instant just before the body hits the earth

(4) It remains constant all through

Sol. Answer (3)

$P = \vec{F} \cdot \vec{v} = Fv\cos\theta$

Just before hitting θ is zero and both F, v are maximum.

6. The instantaneous angular position of a point on a rotating wheel is given by the equation $\theta(t) = 2t^3 - 6t^2$. The torque on the wheel becomes zero at

(1) $t = 2$ s (2) $t = 1$ s

(3) $t = 0.2$ s (4) $t = 0.25$ s

Sol. Answer (2)

Torque zero means, α zero

$\therefore \quad \frac{d^2\theta}{dt^2} = 0$

$\Rightarrow \quad 12t - 12 = 0$

$\therefore \quad t = 1$ second

7. A particle moves in a circle of radius 5 cm with constant speed and time period 0.2 π s. The acceleration of the particle is

(1) 5 m/s^2 (2) 15 m/s^2

(3) 25 m/s^2 (4) 36 m/s^2

Sol. Answer (1)

$$a = \omega^2 R = \left(\frac{2\pi}{0.2\,\pi}\right)^2 \left(5 \times 10^{-2}\right) = 5 \text{ m/s}^2$$

8. A body of mass M hits normally a rigid wall with velocity V and bounces back with the same velocity. The impulse experienced by the body is

(1) Zero (2) MV

(3) 1.5 MV (4) 2 MV

Sol. Answer (4)

Impulse = $MV - (-MV) = 2\ MV$

9. A planet moving along an elliptical orbit is closest to the sun at a distance r_1 and farthest away at a distance of r_2. If v_1 and v_2 are the linear velocities at these points respectively. Then the ratio $\frac{v_1}{v_2}$ is

(1) $\frac{r_1}{r_2}$ (2) $\left(\frac{r_1}{r_2}\right)^2$

(3) $\frac{r_2}{r_1}$ (4) $\left(\frac{r_2}{r_1}\right)^2$

Sol. Answer (3)

$v_1 r_1 = v_2 r_2$ ($\because$ angular momentum is constant)

10. A radioactive nucleus of mass M emits a photon of frequency ν and the nucleus recoils. The recoil energy will be

(1) $h\nu$ (2) $Mc^2 - h\nu$

(3) $\frac{h^2\nu^2}{2Mc^2}$ (4) Zero

Sol. Answer (3)

$$E = \frac{(\text{momentum})^2}{2M} = \frac{\left(\frac{h\nu}{c}\right)^2}{2M}$$

11. The potential energy of a system increases if work is done

(1) Upon the system by a conservative force (2) Upon the system by a non-conservative force

(3) By the system against a conservative force (4) By the system against a non-conservative force

Sol. Answer (3)

By definition

12. A body is moving with velocity 30 m/s towards east. After 10 seconds its velocity becomes 40 m/s towards north. The average acceleration of the body is

(1) 5 m/s^2 (2) 1 m/s^2

(3) 7 m/s^2 (4) $\sqrt{7}$ m/s^2

Sol. Answer (1)

$$a = \frac{|\vec{v}_f - \vec{v}_i|}{t} = \frac{\sqrt{30^2 + 40^2}}{10} = 5 \text{ m/s}^2$$

13. A missile is fired for maximum range with an initial velocity of 20 m/s. If g = 10 m/s^2, the range of the missile is

(1) 20 m (2) 40 m

(3) 50 m (4) 60 m

Sol. Answer (2)

$$R_{max} = \frac{u^2}{g} = \frac{(20)^2}{10} = 40 \text{ m}$$

14.

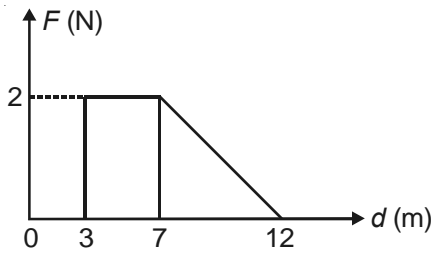

Force F on a particle moving in a straight line varies with distance d as shown in the figure. The work done on the particle during its displacement of 12 m is

(1) 13 J
(2) 18 J
(3) 21 J
(4) 26 J

Sol. Answer (1)

Work = Area under ($F - d$) graph

= 8 + 5 = 13 J

15. A charge Q is enclosed by a Gaussian spherical surface of radius R. If the radius is doubled, then the outward electric flux will

(1) Be doubled
(2) Increase four times
(3) Be reduced to half
(4) Remain the same

Sol. Answer (4)

$\phi_E = \dfrac{Q_{enclosed}}{\varepsilon_0}$, $Q_{enclosed}$ remains unchanged

16.

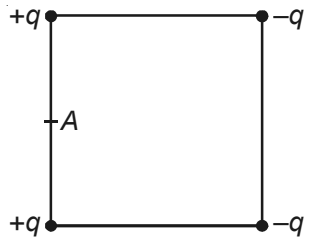

Four electric charges $+q$, $+q$, $-q$ and $-q$ are placed at the corners of a square of side $2L$ (see figure). The electric potential at point A, midway between the two charges $+q$ and $+q$, is

(1) Zero
(2) $\dfrac{1}{4\pi\varepsilon_0}\dfrac{2q}{L}(1+\sqrt{5})$
(3) $\dfrac{1}{4\pi\varepsilon_0}\dfrac{2q}{L}\left(1+\dfrac{1}{\sqrt{5}}\right)$
(4) $\dfrac{1}{4\pi\varepsilon_0}\dfrac{2q}{L}\left(1-\dfrac{1}{\sqrt{5}}\right)$

Sol. Answer (4)

$$V = \frac{2Q}{4\pi\varepsilon_0 L} - \frac{2Q}{4\pi\varepsilon_0 L\sqrt{5}} = \frac{2Q}{4\pi\varepsilon_0 L}\left[1-\frac{1}{\sqrt{5}}\right]\text{volt}$$

17. A parallel plate condenser has a uniform electric field E (V/m) in the space between the plates. If the distance between the plates is d (m) and area of each plate is A (m^2) the energy (joules) stored in the condenser is

(1) $\frac{1}{2}\varepsilon_0 E^2 Ad$

(2) $E^2 Ad/\varepsilon_0$

(3) $\frac{1}{2}\varepsilon_0 E^2$

(4) $\varepsilon_0 EAd$

Sol. Answer (1)

Direct formula : (energy density = $\frac{1}{2}\varepsilon_0 E^2$) × volume

18.

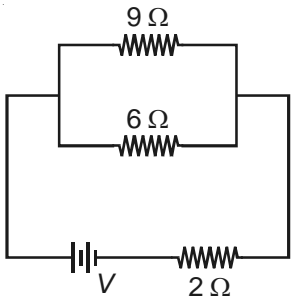

If power dissipated in the 9 Ω resistor in the circuit shown is 36 Watt, the potential difference across the 2 Ω resistor is

(1) 2 Volt

(2) 4 Volt

(3) 8 Volt

(4) 10 Volt

Sol. Answer (4)

Current in 9Ω is 2A, so that in 6Ω is 3A. Total current is 2 + 3 = 5A. Potential drop = 5 × 2 = 10V

19. A current of 2 A flows through a 2 Ω resistor when connected across a battery. The same battery supplies a current of 0.5 A when connected across a 9 Ω resistor. The internal resistance of the battery is

(1) 1 Ω

(2) 0.5 Ω

(3) 1/3 Ω

(4) 1/4 Ω

Sol. Answer (3)

$$2 = \frac{\varepsilon}{2+r}$$

$$0.5 = \frac{\varepsilon}{9+r}$$

$$\text{or, } \frac{2}{0.5} = \frac{9+r}{2+r} \quad \therefore r = \frac{1}{3}\Omega$$

20. The rate of increase of thermo e.m.f. with temperature at the neutral temperature of a thermocouple

(1) Is negative

(2) Is positive

(3) Is zero

(4) Depends upon the choice of the two materials of the thermocouple

Sol. Answer (3)

Slope is zero at neutral temperature.

21.

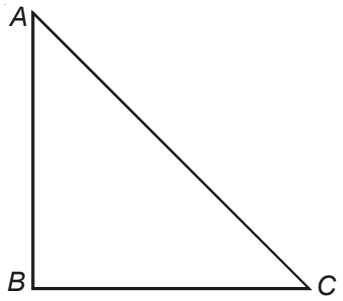

A current carrying closed loop in the form of a right angle isosceles triangle *ABC* is placed in a uniform magnetic field acting along *AB*. If the magnetic force on the arm *BC* is $\vec{F}$, the force on the arm *AC* is

(1) $\sqrt{2}\vec{F}$ (2) $-\sqrt{2}\vec{F}$

(3) $-\vec{F}$ (4) $\vec{F}$

Sol. Answer (3)

$\vec{F} = I\vec{L} \times \vec{B}$

22. The power obtained in a reactor using U^{235} disintegration is 1000 kW. The mass decay of U^{235} per hour is

(1) 1 microgram (2) 10 microgram

(3) 20 microgram (4) 40 microgram

Sol. Answer (4)

$E = mc^2$

$1000 \times 10^3 \times 3600 = m(3 \times 10^8)^2$

23. There are four light-weight-rod samples, *A*, *B*, *C*, *D* separately suspended by threads. A bar magnet is slowly brought near each sample and the following observations are noted

(i) *A* is feebly repelled

(ii) *B* is feebly attracted

(iii) *C* is strongly attracted

(iv) *D* remains unaffected

Which one of the following is true?

(1) *A* is of a non-magnetic material (2) *B* is of a paramagnetic material

(3) *C* is of a diamagnetic material (4) *D* is of a ferromagnetic material

Sol. Answer (2)

Diamagnetic will be feebly repelled. Paramagnetic will be feebly attracted. Ferromagnetic will be strongly attracted.

24. The electric and the magnetic field, associated with an e.m. wave, propagating along the +*z*-axis, can be represented by

(1) $\left[\vec{E} = E_0\hat{j}, \vec{B} = B_0\hat{k}\right]$ (2) $\left[\vec{E} = E_0\hat{i}, \vec{B} = B_0\hat{j}\right]$

(3) $\left[\vec{E} = E_0\hat{k}, \vec{B} = B_0\hat{i}\right]$ (4) $\left[\vec{E} = E_0\hat{j}, \vec{B} = B_0\hat{i}\right]$

Sol. Answer (2)

$\vec{E} \times \vec{B}$ points in the direction of wave propagation.

25. A uniform electric field and a uniform magnetic field are acting along the same direction in certain region. If an electron is projected in the region such that its velocity is pointed along direction of fields, then the electron

(1) Will turn towards left of direction of motion
(2) Will turn towards right of direction of motion
(3) Speed will decrease
(4) Speed will increase

Sol. Answer (3)

B field will not apply any force. *E* field will apply a force opposite to velocity of the electron hence, speed will decrease.

26.

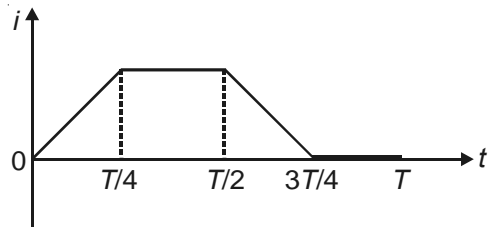

The current *i* in a coil varies with time as shown in the figure. The variation of induced emf with time would be

(1)
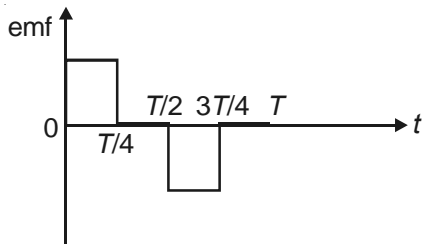

(2)
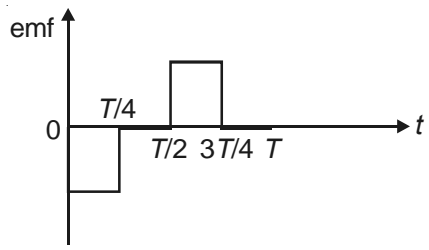

(3)
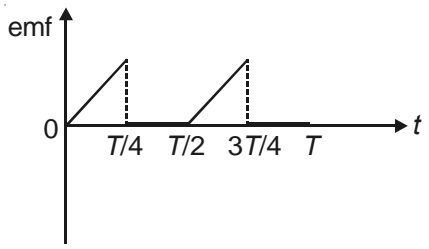

(4)
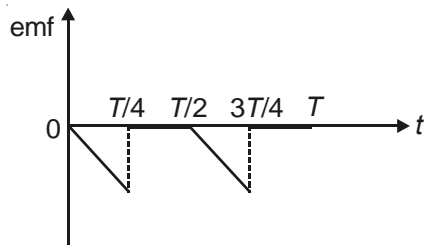

Sol. Answer (2)

$$\varepsilon \propto -\frac{di}{dt}$$

27. In an ac circuit an alternating voltage $e = 200\sqrt{2}\sin 100t$ volts is connected to capacitor of capacity 1 μF. The r.m.s. value of the current in the circuit is

(1) 20 mA
(2) 10 mA
(3) 100 mA
(4) 200 mA

Sol. Answer (1)

$$I_{RMS} = \frac{\varepsilon_0 / \sqrt{2}}{1/\omega C} = 200 \times 100 \times 10^{-6}\ \text{A}$$

28. An ac voltage is applied to a resistance R and inductor L in series. If R and the inductive reactance are both equal to 3 Ω, the phase difference between the applied voltage and the current in the circuit is

(1) Zero
(2) $\pi/6$
(3) $\pi/4$
(4) $\pi/2$

Sol. Answer (3)

$\tan\theta = \frac{X_L}{R} = 1 \therefore \phi = 45°$ or $\pi/4$

29. When 1 kg of ice at 0°C melts to water at 0° C, the resulting change in its entropy, taking latent heat of ice to be 80 cal/°C is

(1) 293 cal/K
(2) 273 cal/K
(3) 8×10^4 cal/K
(4) 80 cal/K

Sol. Answer (1)

$\Delta S = \frac{\Delta Q}{T} = \frac{80 \times 1000}{273} \approx 293$ cal/K

30. During an isothermal expansion, a confined ideal gas does –150 J of work against its surrounding. This implies that

(1) 150 J of heat has been added to the gas
(2) 150 J of heat has been removed from the gas
(3) 300 J of heat has been added to the gas
(4) No heat is transferred because the process is isothermal

Sol. Answer (2)

$\Delta Q = \Delta U + \Delta W$
$\Delta Q = O - 150$ J
So, heat has been given by the system

31.

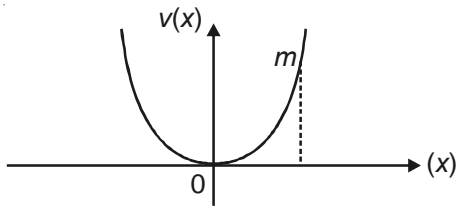

A particle of mass m is released from rest and follows a parabolic path as shown. Assuming that the displacement of the mass from the origin is small, which graph correctly depicts the position of the particle as a function of time?

(1)
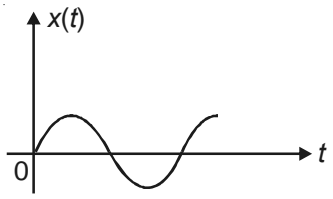

(2)
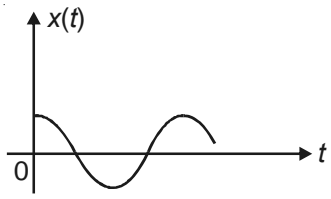

(3)
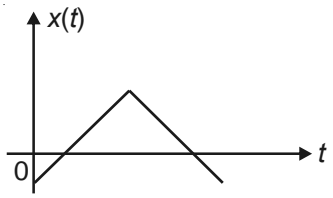

(4)
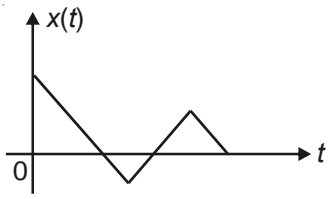

Sol. Answer (2)

Motion given here is SHM starting from rest.

32. Two waves are represented by the equations $y_1 = a\sin(\omega t + kx + 0.57)m$ and $y_2 = a\cos(\omega t + kx)m$, where x is in meter and t in s. The phase difference between them is

(1) 0.57 radian
(2) 1.0 radian
(3) 1.25 radian
(4) 1.57 radian

Sol. Answer (2)

$y_2 = a \sin (wt + kx + \frac{\pi}{2})$

$y_1 = a \sin (wt + kx + 0.57)$

Phase difference = $\frac{\pi}{2} - 0.57 = 1$ radian

33. Out of the following functions representing motion of a particle which represents SHM?

(A) $y = \sin\omega t - \cos\omega t$
(B) $y = \sin^3\omega t$
(C) $y = 5\cos\left(\frac{3\pi}{4} - 3\omega t\right)$
(D) $y = 1 + \omega t + \omega^2 t^2$

(1) Only (A) and (B)
(2) Only (A)
(3) Only (D) does not represent SHM
(4) Only (A) and (C)

Sol. Answer (4)

For SHM, $\frac{d^2y}{dt^2} \propto -y$

34. Sound waves travel at 350 m/s through a warm air and at 3500 m/s through brass. The wavelength of a 700 Hz acoustic wave as it enters brass from warm air

(1) Decreases by a factor 20
(2) Decreases by a factor 10
(3) Increases by a factor 20
(4) Increases by a factor 10

Sol. Answer (4)

$\because$ frequency is same in both the medium

$\therefore \lambda \propto$ speed

35. The decreasing order of wavelength of infrared, microwave, ultraviolet and gamma rays is

(1) Infrared, microwave, ultraviolet, gamma rays
(2) Microwave, infrared, ultraviolet, gamma rays
(3) Gamma rays, ultraviolet, infrared, microwaves
(4) Microwaves, gamma rays, infrared, ultraviolet

Sol. Answer (2)

Fact based question

36. The wavelength of the first line of Lyman series for hydrogen atom is equal to that of the second line of Balmer series for a hydrogen like ion. The atomic number Z of hydrogen like ion is

(1) 2
(2) 3
(3) 4
(4) 1

Sol. Answer (1)

$$\left(1 - \frac{1}{4}\right) = z^2\left[\frac{1}{4} - \frac{1}{16}\right]$$

$\therefore z = 2$

37. Which of the following is not due to total internal reflection?

(1) Brilliance of diamond

(2) Working of optical fibre

(3) Difference between apparent and real depth of a pond

(4) Mirage on hot summer days

Sol. Answer (3)

Real & apparent depth are explained on the basis of refraction only. TIR not involved here.

38. A biconvex lens has a radius of curvature of magnitude 20 cm. Which one of the following options describe best the image formed of an object of height 2 cm placed 30 cm from the lens?

(1) Real, inverted, height = 1 cm

(2) Virtual, upright, height = 1 cm

(3) Virtual, upright, height = 0.5 cm

(4) Real, inverted, height = 4 cm

Sol. Answer (4)

In general we have assumed $\mu = 1.5$

so, $f = 20$cm and calculate $v = 60$ cm

so, magnification is $\frac{v}{u} = -2$

$$\frac{|h_i|}{|h_o|} = 2$$

$|h_i| = 2 \times |h_0|$

39. In photoelectric emission process from a metal of work function 1.8 eV, the kinetic energy of most energetic electrons is 0.5 eV. The corresponding stopping potential is

(1) 2.3 V

(2) 1.8 V

(3) 1.3 V

(4) 0.5 V

Sol. Answer (4)

$eV = KE_{max}$

40. Electrons used in an electron microscope are accelerated by a voltage of 25 kV. If the voltage is increased to 100 km then the de-Broglie wavelength associated with the electrons would

(1) Increase by 4 times

(2) Increase by 2 times

(3) Decrease by 2 times

(4) Decrease by 4 times

Sol. Answer (3)

$$\lambda \propto \frac{1}{\sqrt{\text{volt}}}$$

41. Light of two different frequencies whose photons have energies 1 eV and 2.5 eV respectively illuminate a metallic surface whose work function is 0.5 eV successively. Ratio of maximum speeds of emitted electrons will be

(1) 1 : 5

(2) 1 : 4

(3) 1 : 2

(4) 1 : 1

Sol. Answer (3)

$$\frac{v_1}{v_2} = \sqrt{\frac{1-0.5}{2.5-0.5}} = \frac{1}{2}$$

42. In the Davisson and Germer experiment, the velocity of electrons emitted from the electron gun can be increased by

(1) Decreasing the potential difference between the anode and filament

(2) Increasing the potential difference between the anode and filament

(3) Increasing the filament current

(4) Decreasing the filament current

Sol. Answer (2)

Fact

43. The half life of a radioactive isotope X is 50 years. It decays to another element Y which is stable. The two elements X and Y were found to be in the ratio of 1 : 15 in a sample of a given rock. The age of the rock was estimated to be

(1) 100 years (2) 150 years

(3) 200 years (4) 250 years

Sol. Answer (3)

After t second fractional amount of X left is $\frac{1}{16}$ or $\left(\frac{1}{2}\right)^4$

$\therefore\ t = 4 \times T_{1/2}$

$t = 4 \times 50$

$= 200$ years

44. Photoelectric emission occurs only when the incident light has more than a certain minimum

(1) Frequency (2) Power

(3) Wavelength (4) Intensity

Sol. Answer (1)

Concept of threshold frequency

45. Fusion reaction takes place at high temperature because

(1) Molecules break up at high temperature

(2) Nuclei break up at high temperature

(3) Atoms get ionised at high temperature

(4) Kinetic energy is high enough to overcome the coulomb repulsion between nuclei

Sol. Answer (4)

Fact

46. A nucleus ${}^{m}_{n}X$ emits one α particle and two β-particles. The resulting nucleus is

(1) ${}^{m-4}_{n-2}Y$ (2) ${}^{m-6}_{n-4}Z$

(3) ${}^{m-6}_{n}Z$ (4) ${}^{m-4}_{n}X$

Sol. Answer (4)

α emission decreases mass number by 4 and atomic number by 2. One β^- emission increases atomic number by one but leaves mass number unchanged.

47. A transistor is operated in common emitter configuration at $V_C = 2$ V such that a change in the base current from 100 μA to 300 μA produces a change in the collector current from 10 mA to 20 mA. The current gain is

(1) 25 (2) 50

(3) 75 (4) 100

Sol. Answer (2)

Current gain $\beta = \dfrac{(20-10)\times 10^{-3}}{(300-100)\times 10^{-6}} = 50$

48. If a small amount of antimony is added to germanium crystal

(1) Its resistance is increased

(2) It becomes a p-type semiconductor

(3) The antimony becomes an acceptor atom

(4) There will be more free electrons than hole in the semiconductor

Sol. Answer (4)

Addition of antimony will make it an N-type semiconductor

49. In forward biasing of the p-n junction

(1) The positive terminal of the battery in connected to p-side and the depletion region becomes thin

(2) The positive terminal of the battery is connected to p-side and the depletion region becomes thick

(3) The positive terminal of the battery is connected to n-side and the depletion region becomes thin

(4) The positive terminal of the battery is connected to n-side and the depletion region becomes thick

Sol. Answer (1)

Fact

50. Symbolic representation of four logic gates are shown as

(i) 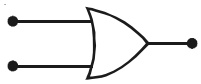

(ii) 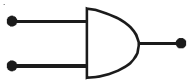

(iii) 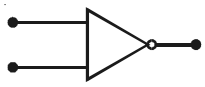

(iv) 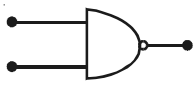

Pick out which ones are for AND, NAND and NOT gates, respectively :

(1) (ii), (iv) and (iii) (2) (ii), (iii) and (iv)

(3) (iii), (ii) and (i) (4) (iii), (ii) and (iv)

Sol. Answer (1)

Fact

51. The total number of atomic orbitals in fourth energy level of an atom is

(1) 4 (2) 8

(3) 16 (4) 32

Sol. Answer (3)

Number of atomic orbitals in an orbit = $n^2 = 4^2 = 16$

52. The electrode potentials for $Cu^{2+}_{(aq)} + e^- \rightarrow Cu^+_{(aq)}$ and $Cu^+_{(aq)} + e^- \rightarrow Cu_{(s)}$ are +0.15 V and +0.50 V respectively. The value of $E^o_{Cu^{2+}/Cu}$ will be

(1) 0.150 V (2) 0.500 V

(3) 0.325 V (4) 0.650 V

Sol. Answer (3)

$\Delta G_3 = \Delta G_1 + \Delta G_2$

$\Rightarrow -2\ FE° = -1F \times 0.15 + (-1F \times 0.50)$

$\Rightarrow -2\ FE° = -0.15F - 0.50\ F$

$\Rightarrow -2\ FE° = -F\ (0.15 + 0.50)$

$\therefore\ E° = \frac{0.65}{2} = 0.325$ volt

53. Mole fraction of the solute in a 1.00 molal aqueous solution is

(1) 1.7700 (2) 0.1770

(3) 0.0177 (4) 0.0344

Sol. Answer (3)

Mole fraction of solute = $\frac{1}{56.55} = 0.0177$

54. By what factors does the average velocity of a gaseous molecule increase when the temperature (in Kelvin) is doubled?

(1) 1.4 (2) 2.0

(3) 2.8 (4) 4.0

Sol. Answer (1)

Average velocity = $\sqrt{\frac{8RT}{\pi M}}$

55. A buffer solution is prepared in which the concentration of NH_3 is 0.30 M and the concentration of NH_4^+ is 0.20 M. If the equilibrium constant, K_b for NH_3 equals 1.8×10^{-5}, what is the pH of this solution?

(1) 8.73 (2) 9.08

(3) 9.43 (4) 11.72

Sol. Answer (3)

$p^{OH} = pK_b + \log \frac{[Salt]}{[Base]} = 4.74 + \log \frac{0.20}{0.30} = 4.74 + (0.301 - 0.477)$

$= 4.74 - 0.176 = 4.56$

$\therefore\ PH = 14 - 4.56 = 9.44$

56. Two gases A and B having the same volume diffuse through a porous partition in 20 and 10 seconds respectively. The molecular mass of A is 49 u. Molecular mass of B will be

(1) 25.00 u
(2) 50.00 u
(3) 12.25 u
(4) 6.50 u

Sol. Answer (3)

$$\frac{r_A}{r_B} = \sqrt{\frac{M_B}{M_A}}$$

$$\Rightarrow \frac{v_A}{t_A} \times \frac{t_B}{v_B} = \sqrt{\frac{M_B}{M_A}}$$

$$\Rightarrow \frac{10}{20} = \sqrt{\frac{M_B}{49}}$$

$$\Rightarrow \frac{1}{4} = \frac{M_B}{49}$$

$$\therefore M_B = \frac{49}{4} = 12.25$$

57. Which of the following is correct option for free expansion of an ideal gas under adiabatic condition?

(1) $q = 0, \Delta T < 0, w \neq 0$
(2) $q = 0, \Delta T \neq 0, w = 0$
(3) $q \neq 0, \Delta T = 0, w = 0$
(4) $q = 0, \Delta T = 0, w = 0$

Sol. Answer (4)

For an ideal gas, for free expansion

$q = 0; \Delta T = 0$ & $w = 0$

58. For the reaction $N_2(g) + O_2(g) \rightleftharpoons 2NO(g)$, the equilibrium constant is K_1. The equilibrium constant is K_2 for the reaction $2NO(g) + O_2(g) \rightleftharpoons 2NO_2(g)$. What is K for the reaction $NO_2(g) \rightleftharpoons \frac{1}{2}N_2(g) + O_2(g)$?

(1) $\frac{1}{(K_1K_2)}$
(2) $\frac{1}{(2K_1K_2)}$
(3) $\frac{1}{(4K_1K_2)}$
(4) $\left[\frac{1}{K_1K_2}\right]^{1/2}$

Sol. Answer (4)

$N_2(g) + O_2(g) \rightleftharpoons 2NO(g); K_1$

$2NO(g) + O_2(g) \rightleftharpoons 2NO_2(g); K_2$

$N_2(g) + 2O_2(g) \rightleftharpoons 2\,NO_2\,(g); K = K_1 \times K_2$

$\therefore$ For $NO_2(q) \rightleftharpoons \frac{1}{2}N_2(g) + O_2(g); K' = \left[\frac{1}{K_1.K_2}\right]^{\frac{1}{2}}$

59. If x is amount of adsorbate and m is amount of adsorbent, which of the following relations is not related to adsorption process?

(1) $\frac{x}{m} = p \times T$

(2) $\frac{x}{m} = f(p)$ at constant T

(3) $\frac{x}{m} = f(T)$ at constant p

(4) p = f(T) at constant $\left(\frac{x}{m}\right)$

Sol. Answer (1)

x/m = P × T is the incorrect relation

60. If the enthalpy change for the transition of liquid water to steam is 30 kJ mol^{-1} at 27°C, the entropy change for the process would be

(1) 100 J mol^{-1} K^{-1}

(2) 10 J mol^{-1} K^{-1}

(3) 1.0 J mol^{-1} K^{-1}

(4) 0.1 J mol^{-1} K^{-1}

Sol. Answer (1)

$$\Delta S_{vap} = \frac{\Delta H_{vap}}{T} = \frac{30 KJmol^{-1}}{300K} = 100 \text{ J mol}^{-1} \text{ K}^{-1}$$

61. The van't Hoff factor i for a compound which undergoes dissociation in one solvent and association in other solvent is respectively

(1) Greater than one and greater than one

(2) Less than one and greater than one

(3) Less than one and less than one

(4) Greater than one and less than one

Sol. Answer (4)

Fact

62. Standard electrode potential for Sn^{4+}/Sn^{2+} couple is +0.15 V and that for the Cr^{3+}/Cr couple is –0.74 V. These two couples in their standard state are connected to make a cell. The cell potential will be

(1) +1.83 V

(2) +1.19 V

(3) +0.89 V

(4) +0.18 V

Sol. Answer (3)

$E^o_{cell} = E^o_{cathode(RP)} - E^o_{anode(RP)}$

= 0.15 – (–0.74)

= +0.89 V

63. A gaseous mixture was prepared by taking equal mole of CO and N_2. If the total pressure of the mixture was found 1 atmosphere, the partial pressure of the nitrogen (N_2) in the mixture is

(1) 1 atm

(2) 0.5 atm

(3) 0.8 atm

(4) 0.9 atm

Sol. Answer (2)

Fact

64. If the E^o_{cell} for a given reaction has a negative value, then which of the following gives the correct relationships for the values of $\Delta G°$ and K_{eq}?

(1) $\Delta G° > 0;\ K_{eq} < 1$

(2) $\Delta G° > 0;\ K_{eq} > 1$

(3) $\Delta G° < 0;\ K_{eq} > 1$

(4) $\Delta G° < 0;\ K_{eq} < 1$

Sol. Answer (1)

$\because \Delta G° = -nFE°$

& $\Delta G° = -RT \log_e K_{eq}$

65. The freezing point depression constant for water is $-1.86°Cm^{-1}$. If 5.00 g Na_2SO_4 is dissolved in 45.0 g H_2O, the freezing point is changed by –3.82°C. Calculate the van't Hoff factor for Na_2SO_4

(1) 0.381

(2) 2.05

(3) 2.63

(4) 3.11

Sol. Answer (3)

Using, $\Delta T_f = i \times K_f \times m$

$$i = \frac{\Delta T_f \times W_A}{K_f \times n_B \times 1000} = \frac{3.82 \times 45}{1.86 \times \left(\frac{5}{142}\right) \times 1000} = 2.63$$

66. The energies E_1 and E_2 of two radiations are 25 eV and 50 eV respectively. The relation between their wavelengths i.e. λ_1 and λ_2 will be

(1) $\lambda_1 = \frac{1}{2}\lambda_2$

(2) $\lambda_1 = \lambda_2$

(3) $\lambda_1 = 2\lambda_2$

(4) $\lambda_1 = 4\lambda_2$

Sol. Answer (3)

$\lambda_1 = 2\lambda_2$

67. Standard electrode potential of three metals X, Y and Z are –1.2 V, +0.5 V and –3.0 V respectively. The reducing power of these metals will be

(1) X > Y > Z

(2) Y > Z > X

(3) Y > X > Z

(4) Z > X > Y

Sol. Answer (4)

Z > X > Y; higher the reduction potential lesser the reducing power

68. Which one of the following statements for the order of a reaction is incorrect?

(1) Order of reaction is always whole number

(2) Order can be determined only experimentally

(3) Order is not influenced by stoichiometric coefficient of the reactants

(4) Order of reaction is sum of power to the concentration terms of reactants to express the rate of reaction

Sol. Answer (1)

Fact

69. Enthalpy change for the reaction, $4H_{(g)} \rightarrow 2H_{2(g)}$ is –869.6 kJ. The dissociation energy of H – H bond is

(1) +217.4 kJ
(2) –434.8 kJ
(3) –869.6 kJ
(4) +434.8 kJ

Sol. Answer (4)

The dissociation energy of H–H bond is = $\frac{869.6}{2}$ = 434.8KJ

70. If n = 6, the correct sequence of filling of electrons will be

(1) $ns \rightarrow np(n-1)d \rightarrow (n-2)f$
(2) $ns \rightarrow n(n-2)f \rightarrow (n-1)d \rightarrow np$
(3) $ns \rightarrow (n-1)d \rightarrow (n-2)f \rightarrow np$
(4) $ns \rightarrow (n-2)f \rightarrow np \rightarrow (n-1)d$

Sol. Answer (2)
Fact

71. Which of the following compounds has the lowest melting point?

(1) CaF_2
(2) $CaCl_2$
(3) $CaBr_2$
(4) CaI_2

Sol. Answer (4)
CaI_2 has lowest melting point

72. Which of the following pairs of metals is purified by van Arkel method?

(1) Ni and Fe
(2) Ga and In
(3) Zr and Ti
(4) Ag and Au

Sol. Answer (3)
Zr and Ti are purified by van Arkel method

73. The correct order of increasing bond length of C – H, C – O, C – C and C = C is

(1) $C-H < C-O < C-C < C=C$
(2) $C-H < C=C < C-O < C-C$
(3) $C-C < C=C < C-O < C-H$
(4) $C-O < C-H < C-C < C=C$

Sol. Answer (2)
Fact

74. Acidified $K_2Cr_2O_7$ solution turns green when Na_2SO_3 is added to it. This is due to the formation of

(1) $CrSO_4$
(2) $Cr_2(SO_4)_3$
(3) CrO_4^{2-}
(4) $Cr_2(SO_3)_3$

Sol. Answer (2)
$K_2Cr_2O_7 + 3\ Na_2SO_3 + 4H_2SO_4 \rightarrow 3\ Na_2SO_4 + K_2SO_4 + Cr_2\ (SO_4)_3$

75. For the four successive transition elements (Cr, Mn, Fe and Co), the stability of + 2 oxidation state will be there in which of the following order?

(1) Cr > Mn > Co > Fe
(2) Mn > Fe > Cr > Co
(3) Fe > Mn > Co > Cr
(4) Co > Mn > Fe > Cr

(At. nos. Cr = 24, Mn = 25, Fe = 26, Co = 27)

Sol. Answer (2)
On the basis of electrode potentials, the correct order is Mn > Fe > Cr > Co

76. Which of the two ions from the list given below that have the geometry that is explained by the same hybridization of orbitals, $NO_2^-, NO_3^-, NH_2^-, NH_4^+, SCN^-$?

(1) NO_2^- and NH_2^- (2) NO_2^- and NO_3^-

(3) NH_4^+ and NO_3^- (4) SCN^- and NH_2^-

Sol. Answer (2)

$NO_2^{(-)}$ and $NO_3^{(-)}$ both have same hybridisation

77. Which of the following elements is present as the impurity to the maximum extent in the pig iron?

(1) Phosphorus (2) Manganese

(3) Carbon (4) Silicon

Sol. Answer (3)

Fact

78. Which of the following is least likely to behave is Lewis base?

(1) OH^- (2) H_2O

(3) NH_3 (4) BF_3

Sol. Answer (4)

BF_3 is an electron deficient species

79. Which one of the following is present as an active ingredient in bleaching powder for bleaching action?

(1) $CaCl_2$ (2) $CaOCl_2$

(3) $Ca(OCl)_2$ (4) CaO_2Cl

Sol. Answer (3)

Fact

80.

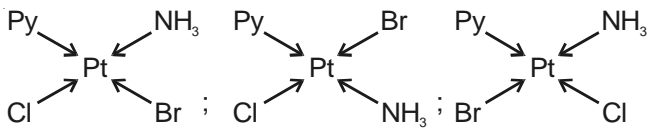

The complex, [Pt (Py) (INH_3) Br Cl] will have how many geometrical isomers?

(1) 2 (2) 3

(3) 4 (4) 0

Sol. Answer (2)

81.

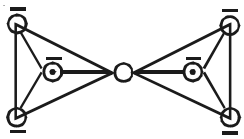

Name the type of the structure of silicate in which one oxygen atom of $[SiO_4]^{4-}$ is shared?

(1) Three dimensional (2) Linear chain silicate

(3) Sheet silicate (4) Pyrosilicate

Sol. Answer (4)

82. The complexes $[Co(NH_3)_6][Cr(CN)_6]$ and $[Cr(NH_3)_6][Co(CN)_6]$ are the examples of which type of isomerism?

(1) Geometrical isomerism
(2) Linkage isomerism
(3) Ionization isomerism
(4) Coordination isomerism

Sol. Answer (4)

Co-ordination isomerism

83. The d-electron configurations of Cr^{2+}, Mn^{2+}, Fe^{2+} and Co^{2+} are d^4, d^5, d^6 and d^7 respectively. Which one of the following will exhibit minimum paramagnetic behaviour?

(1) $[Cr(H_2O)_6]^{2+}$
(2) $[Mn(H_2O)_6]^{2+}$
(3) $[Fe(H_2O)_6]^{2+}$
(4) $[Co(H_2O)_6]^{2+}$

(At. nos. Cr = 24, Mn = 25, Fe = 26, Co = 27)

Sol. Answer (4)

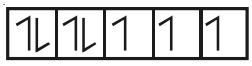

$Co^{2+} \rightarrow 3d^7\ 4s^\circ$

; having minimum no. of unpaired electrons

84. Of the following complex ions, which is diamagnetic in nature?

(1) $[CoF_6]^{3-}$
(2) $[NiCl_4]^{2-}$
(3) $[Ni(CN)_4]^{2-}$
(4) $[CuCl_4]^{2-}$

Sol. Answer (3)

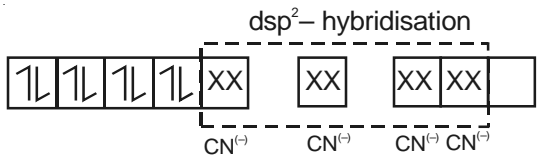

Ni has dsp^2 hybridisation where $CN^{(-)}$ is a strong ligand

85. Which of the following has the minimum bond length?

(1) O_2
(2) O_2^+
(3) O_2^-
(4) O_2^{2-}

Sol. Answer (2)

$O_2^{(+)}$ has B.O 2.5 and B.O $\propto \dfrac{1}{\text{Bond length}}$

86. The value of ΔH for the reaction

$X_{2(g)} + 4Y_{2(g)} \rightleftharpoons 2XY_{4(g)}$ is less than zero. Formation of $XY_{4(g)}$ will be favoured at

(1) High pressure and low temperature
(2) High temperature and high pressure
(3) Low pressure and low temperature
(4) High temperature and low pressure

Sol. Answer (1)

Δn_g = –ve and ΔH = –ve

87. Of the following which one is classified as polyester polymer?

(1) Nylon-66 (2) Terylene

(3) Backelite (4) Melamine

Sol. Answer (2)

Terylene is a polyester polymer because it is formed by the monomer units terephthalic acid and ethylene glycol

88.

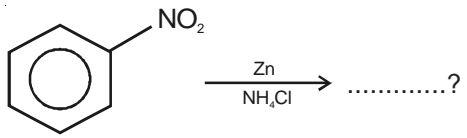

What is the product obtained in the following reaction

(1) 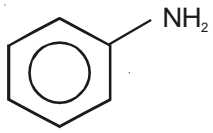

(2) 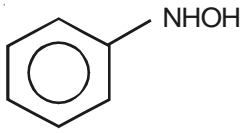

(3) 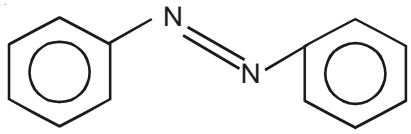

(4) 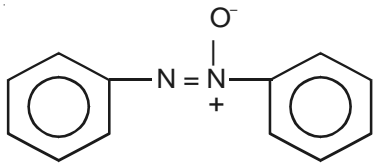

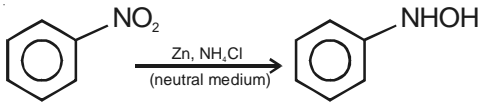

Sol. Answer (2)

89.

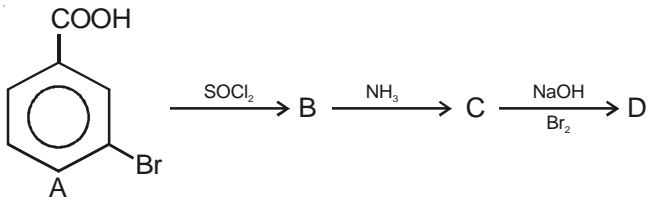

In a set of reactions m-bromobenzoic acid gave a product D. Identify the product D.

(1) 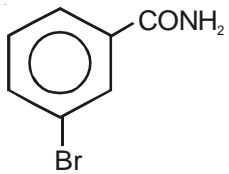

(2) 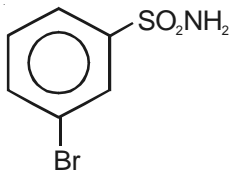

(3) 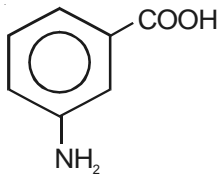

(4) 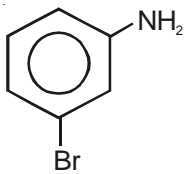

Sol. Answer (4)

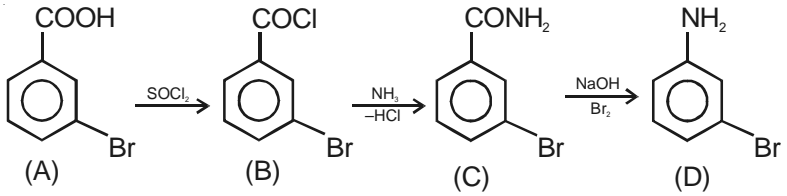

90. In Dumas' method of estimation of nitrogen 0.35 g of an organic compound gave 55 mL of nitrogen collected at 300 K temperature and 715 mm pressure. The percentage composition of nitrogen in the compound would be

(Aqueous tension at 300 K = 15 mm)

(1) 14.45 (2) 15.45

(3) 16.45 (4) 17.45

Sol. Answer (3)

$\frac{P_1V_1}{T_1} = \frac{P_2V_2}{T_2}$, on calculation

V_2 = 46.09 ml

% of N = $\frac{28 \times 46.09 \times 100}{22400 \times 0.35} = 16.45$

91. Which one of the following is most reactive towards electrophilic reagent ?

(1) 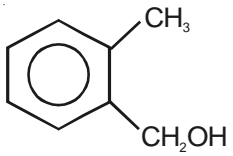

(2) 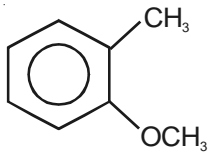

(3) 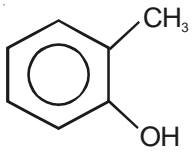

(4) 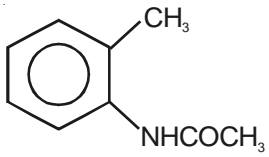

Sol. Answer (3)

+R effect of OH > OCH_3

92. Which one is a nucleophilic substitution reaction among the following?

(1) $CH_3CHO + HCN \longrightarrow CH_3CH(OH)CN$

(2) $CH_3 - CH = CH_2 + H_2O \xrightarrow{H^+} CH_3 - \underset{\underset{OH}{|}}{CH} - CH_3$

(3) $RCHO + R'MgX \rightarrow R - \underset{\underset{OH}{|}}{CH} - R'$

(4) $CH_3 - CH_2 - \overset{\overset{CH_3}{|}}{CH} - CH_2Br + NH_3 \longrightarrow CH_3 - CH_2 - \overset{\overset{CH_3}{|}}{CH} - CH_2NH_2$

Sol. Answer (4)

Fact

93. Considering the state of hybridization of carbon atoms, find out the molecule among the following which is linear?

(1) $CH_3 - CH_2 - CH_2 - CH_3$ (2) $CH_3 - CH = CH - CH_3$

(3) $CH_3 - C \equiv C - CH_3$ (4) $CH_2 = CH - CH_2 - C \equiv CH$

Sol. Answer (3)

$H_3C - \underset{\underset{sp}{\uparrow}}{C} \equiv \underset{\underset{sp}{\uparrow}}{C} - CH_3$

94. In the following reactions,

(a) $CH_3-\underset{}{\overset{CH_3}{\overset{|}{C}}}H-\underset{OH}{\underset{|}{CH}}-CH_3 \xrightarrow{H^+/Heat} \underset{\text{(Major product)}}{A} + \underset{\text{(Minor product)}}{B}$

(b) $A \xrightarrow[\text{in absence of peroxide}]{HBr,\ dark} \underset{\text{(Major Product)}}{C} + \underset{\text{(Minor Product)}}{D}$

The major products (A) and (C) are respectively

(1) $CH_2=\overset{CH_3}{\overset{|}{C}}-CH_2-CH_3$ and $CH_3-\underset{Br}{\underset{|}{\overset{CH_3}{\overset{|}{C}}}}-CH_2-CH_3$

(2) $CH_2=\overset{CH_3}{\overset{|}{C}}-CH_2-CH_3$ and $\underset{Br}{\underset{|}{CH_2}}-\overset{CH_3}{\overset{|}{C}}H-CH_2-CH_3$

(3) $CH_3-\overset{CH_3}{\overset{|}{C}}=CH-CH_3$ and $CH_3-\underset{Br}{\underset{|}{\overset{CH_3}{\overset{|}{C}}}}-CH_2-CH_3$

(4) $CH_3-\overset{CH_3}{\overset{|}{C}}=CH-CH_3$ and $CH_3-\overset{CH_3}{\overset{|}{C}}H-\underset{Br}{\underset{|}{CH}}-CH_3$

Sol. Answer (3)

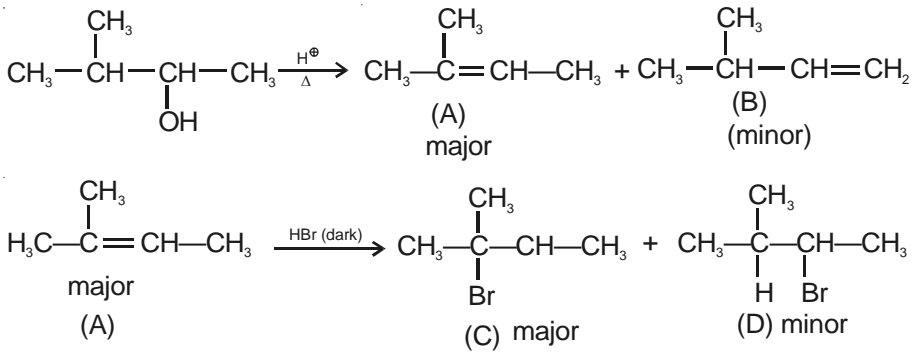

95 The Lassaigne's extract is boiled with conc. HNO_3 while testing for halogens. By doing so it.

(1) Increase the concentration of NO_3^- ions

(2) Decomposes Na_2S and NaCN, if formed

(3) Helps in the precipitation of AgCl

(4) Increases the solubility product of AgCl

Sol. Answer (2)

Fact

96.

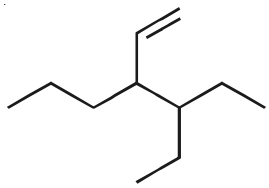

The correct IUPAC name of the compound

is

(1) 3-(1-ethyl propyl) hex-1-ene
(2) 4-Ethyl-3-propyl hex-1-ene
(3) 3-Ethyl-4-ethenyl heptane
(4) 3-Ethyl-4-propyl hex-5-ene

Sol. Answer (2)

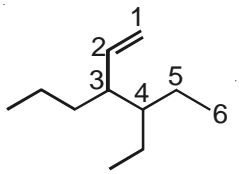

4–Ethyl-3-propylhex-1-ene

97. Clemmensen reduction of a ketone is carried out in the presence of which of the following?

(1) H_2 and Pt as catalyst
(2) Glycol with KOH
(3) Zn-Hg with HCl
(4) $LiAlH_4$

Sol. Answer (3)

$>C=O \xrightarrow[HCl]{Zn\text{-}Hg} >CH_2$; clemmensen reduction

98. Which one of the following is employed as Antithistamine?

(1) Omeprazole
(2) Chloramphenicol
(3) Diphenyl hydramine
(4) Norothindrone

Sol. Answer (3)

Diphenyl hydramine is employed as Antihistamine

99. Which one of the following statements is not true regarding (+) Lactose?

(1) (+) Lactose, $C_{12}H_{22}O_{11}$ contains 8-OH groups
(2) On hydrolysis (+) Lactose gives equal amount of D(+) glucose and D(+) galactose
(3) (+) Lactose is a β-glycoside formed by the union of a molecule of D(+) glucose and a molecule of D(+) galactose
(4) (+) Lactose is reducing sugar and does not exhibit mutarotation

Sol. Answer (4)

(+) lactose is a reducing sugar and it exhibit mutarotation

100. Which one of the following statement is no true?

(1) Oxides of sulphur, nitrogen and carbon are the most widespread air pollutant
(2) pH of drinking water should be between 5.5 – 9.5
(3) Concentration of DO below 6 ppm is good for the growth of fish
(4) Clean water would have a BOD value of less than 5 ppm

Sol. Answer (3)

Fact

101. The "Eyes" of the potato tuber are

(1) Axillary buds (2) Root buds

(3) Flower buds (4) Shoot buds

Sol. Answer (1)

Axillary buds developing at nodes/notch/eyes.

102. Organisms called Methanogens are most abundant in a

(1) Hot spring (2) Sulphur rock

(3) Cattle yard (4) Polluted stream

Sol. Answer (3)

Methanogens are archaebacteria abundant in cattle yard, and paddy fields.

103. Which one of the following have the highest number of species in nature?

(1) Angiosperms (2) Fungi

(3) Insects (4) Birds

Sol. Answer (3)

The largest phylum in animal kingdom is arthropoda, and the largest class is insecta with 7,50,000 species.

104. Archegoniophore is present in

(1) *Funaria* (2) *Marchantia*

(3) *Chara* (4) *Adiantum*

Sol. Answer (2)

Stalk bearing archegonial cluster at tip in *Marchantia* thallus.

105. Compared with the gametophytes of the bryophytes the gametophytes of vascular plants tend to be

(1) Smaller and to have smaller sex organs (2) Smaller but to have larger sex organs

(3) Larger but to have smaller sex organs (4) Larger and to haver larger sex organs

Sol. Answer (1)

Gametophytes are reduced and few celled in all vascular plants.

106. The gametophyte is not an independent, free-living generation in

(1) *Pinus* (2) *Polytrichum*

(3) *Adiantum* (4) *Marchantia*

Sol. Answer (1)

In gymnosperms and angiosperms gametophytes are dependent on sporophyte.

107. Important site for formation of glycoproteins and glycolipids is

(1) Lysosome (2) Vacuole

(3) Golgi apparatus (4) Plastid

Sol. Answer (3)

Golgi complex performs glycosyl transferase activity for addition of glycans on lipids and proteins.

108. Peptide synthesis inside a cell takes place in

(1) Ribosomes
(2) Chloroplast
(3) Mitochondria
(4) Chromoplast

Sol. Answer (1)

Ribosomes are site of peptide bond formation.

109. In eubacteria, a cellular component that resembles eukaryotic cell is

(1) Cell wall
(2) Plasma membrane
(3) Nucleus
(4) Ribosomes

Sol. Answer (2)

Lipoprotein cell membrane is found in both but ribosomes are of different kinds.

110. Mutations can be induced with

(1) Gamma radiations
(2) Infra Red radiations
(3) I A A
(4) Ethylene

Sol. Answer (1)

Mutation can be induced with high energy radiations like UV rays, gamma rays, which cause change in the structure of DNA.

111. A collection of plants and seeds having diverse alleles of all the genes of a crop is called

(1) Genome
(2) Herbarium
(3) Germplasm
(4) Gene library

Sol. Answer (3)

Germplasm can be selected as seed or plantlets for their superior traits.

112. Which one of the following also acts as a catalyst in a bacterial cell?

(1) 23 sr RNA
(2) 5 sr RNA
(3) sn RNA
(4) hn RNA

Sol. Answer (1)

23 S rRNA is catalytic RNA.

113. Which one of the following statements is **correct**?

(1) Flower of tulip is a modified shoot
(2) In tomato, fruit is a capsule
(3) Seeds of orchids have oil-rich endosperms
(4) Placentation in *primose* is basal

Sol. Answer (1)

Tomato — Berry, Orchid seed — no endosperm formation, Primrose — Free central placentation

114. The correct floral formula of chilli is

(1) $\oplus ⚥ K_5 C_5 A_{(5)} G_{\underline{2}}$

(2) $\oplus ⚥ K_{(5)} C_5 A_5 G_{\underline{(2)}}$

(3) $\oplus ⚥ K_{(5)} C_{(5)} A_5 G_{\underline{(2)}}$

(4) $\oplus ⚥ K_{(5)} C_{(5)} A_{(5)} G_{\underline{2}}$

Sol. Answer (3)
Chilli belongs to Solanaceae.

115. Nitrifying bacteria

(1) Reduce nitrates to free nitrogen

(2) Oxidize ammonia to nitrates

(3) Convert free nitrogen to nitrogen compounds

(4) Convert proteins into ammonia

Sol. Answer (2)

$$NH_3 \xrightarrow[\text{Step (1)}]{} NO_2^- \xrightarrow[\text{Step (2)}]{} NO_3^-$$

Step (1) — Nitrification by *Nitrosomonas*
Step (2) — Nitratification by *Nitrocystis*

116. The function of leghaemoglobin in the root nodules of legumes is

(1) Expression of *nif gene*

(2) Inhibition of nitrogenase activity

(3) Oxygen removal

(4) Nodule differentiation

Sol. Answer (3)
LHB is O_2 scavanger.

117. Which one of the following elements in plants is not remobilised?

(1) Sulphur

(2) Phosphorus

(3) Calcium

(4) Potassium

Sol. Answer (3)
Calcium is not remobilised, as it is a structural component in cell.

118. A drupe develops in

(1) Tomato

(2) Mango

(3) Wheat

(4) Pea

Sol. Answer (2)
Tomato — Berry, Wheat — Caryopsis, Pea — Legume

119. Ground tissue includes

(1) All tissues internal to endodermis

(2) All tissues external to endodermis

(3) All tissues except epidermis and vascular bundles

(4) Epidermis and cortex

Sol. Answer (3)
Ground tissue system includes — cortex, endoderm, pericycle and pith.

120. In land plants the guard cells differ from other epidermal cells in having

(1) Chloroplasts

(2) Cytoskeleton

(3) Mitochondria

(4) Endoplasmic reticulum

Sol. Answer (1)
Guard cells are specialised chlorophyllous epidermal cells.

121. The ovary is half inferior in flowers of

(1) Guava (2) Peach

(3) Cucumber (4) Cotton

Sol. Answer (2)
Ovary is half inferior in perigynous flowers.

122. The cork cambium, cork and secondary cortex are collectively called

(1) Phellem (2) Phelloderm

(3) Phellogen (4) Periderm

Sol. Answer (4)
Phellem, phellogen and phelloderm are collectively called periderm.

123. Which one of the following is **wrongly** matched?

(1) *Cassia* – Imbricate aestivation (2) Root pressure – Guttation

(3) *Puccinia* – Smut (4) Root – Exarch protoxylem

Sol. Answer (3)
Puccinia — rust fungi.

124. Flowers are Zygomorphic in

(1) Datura (2) Mustard

(3) Gulmohur (4) Tomato

Sol. Answer (3)
Datura, mustard and tomato have actinomorphic flowers.

125. CAM helps the plants in

(1) Reproduction (2) Conserving water

(3) Secondary growth (4) Disease resistance

Sol. Answer (2)
These are succulent plants with water storing cells.

126. Of the total incident solar radiation the proportion of PAR is

(1) More than 80% (2) About 70%

(3) About 60% (4) Less than 50%

Sol. Answer (4)
Plants capture 2-10% of PAR.

127. A prokaryotic autotrophic nitrogen fixing symbiont found in

(1) *Pisum* (2) *Alnus*

(3) *Cycas* (4) *Cicer*

Sol. Answer (3)
Anabaena cycadae is a BGA found in coralloid roots of *Cycas*.

128. Nucellar polyembryony is reported in species of

(1) *Brassica* (2) *Citrus*

(3) *Gossypium* (4) *Triticum*

Sol. Answer (2)
Nucellus polyembryony is common in *Citrus,* mango and *Opuntia.*

129. Filiform apparatus is a characteristic feature of

(1) Zygote (2) Suspensor

(3) Egg (4) Synergid

Sol. Answer (4)

These are fingure like projections at micropylar end of synergids.

130. What would be the number of chromosomes of the aleurone cells of a plant with 42 chromosomes in its roots tip cells?

(1) 21 (2) 42

(3) 63 (4) 84

Sol. Answer (3)

Aleurone is triploid and root tip is diploid.

131. Wind pollination is common in

(1) Orchids (2) Legumes

(3) Lilies (4) Grasses

Sol. Answer (4)

Wind pollination is common in grasses and gymnosperms.

132. In which one of the following pollination is autogamous?

(1) Cleistogamy (2) Geitonogamy

(3) Xenogamy (4) Chasmogamy

Sol. Answer (1)

Self pollination is favoured by cleistogamy.

133. Mass of living matter at a trophic level in an area at any time is called

(1) Standing state (2) Standing crop

(3) Detritus (4) Humus

Sol. Answer (2)

Standing state represent all non-living matter in an area at a given time.

134. Which one of the following statements is wrong in case of Bhopal tragedy?

(1) It took place in the night of December 2/3/1984

(2) Methyl Isocyanate gas leakage took place

(3) Thousands of human beings died

(4) Radioactive fall out engulfed Bhopal

Sol. Answer (4)

It was not a tragedy related to radioactivity.

135. Secondary sewage treatment is mainly a

(1) Biological process (2) Physical process

(3) Mechanical process (4) Chemical process

Sol. Answer (1)

Secondary sewage treatment involves aerobic and anaerobic microbes.

136. Eutrophication is often seen in

(1) Mountains
(2) Deserts
(3) Fresh water lakes
(4) Ocean

Sol. Answer (3)

It is process of enrichment of lakes by phosphates, nitrates etc.

137. Large Woody Vines are more commonly found in

(1) Alpine forests
(2) Temperate forests
(3) Mangroves
(4) Tropical rainforests

Sol. Answer (4)

Lianas and epiphytes are more common in tropical rain forest.

138. Which one of the following expanded forms of the followings acronyms is correct?

(1) IUCN = International Union for Conservation of Nature and Natural Resources
(2) IPCC = International Panel for Climate Change
(3) UNEP = United Nations Environmental Policy
(4) EPA = Environmental Pollution Agency

Sol. Answer (1)

IPCC — Intergovernmental Panel for Climate Change.

139. Which one of the following statements is correct for secondary succession?

(1) It is similar to primary succession except that it has a relatively fast pace
(2) It begins on a bare rock
(3) It occurs on a deforested site
(4) It follows primary succession

Sol. Answer (3)

Secondary biotic succession occurs in abandoned farm lands, burned or cut forests and lands that have been flooded.

140. Which one of the following shows maximum genetic diversity in India?

(1) Mango
(2) Groundnut
(3) Rice
(4) Maize

Sol. Answer (3)

Rice has more than 50,000 genetically different strains, while mango has 1000 varieties in India.

141. Which one of the following is not a biofertilizer?

(1) Mycorrhiza
(2) *Agrobacterium*
(3) *Rhizobium*
(4) *Nostoc*

Sol. Answer (2)

Agrobacterium is a gene transfer agent.

142. Which one of the following acts as a physiological barrier to the entry of microorganisms in human body?

(1) Skin
(2) Epithelium of Urogenial tract
(3) Tears
(4) Monocytes

Sol. Answer (3)

Physiological barriers to the entry of micro-organisms in human body are tears in eyes, saliva in mouth and HCl in stomach.

143. Which one of the following helps in absorption of phosphorus from soil by plants?

(1) *Anabaena*
(2) *Glomus*
(3) *Rhizobium*
(4) *Frankia*

Sol. Answer (2)

Glomus is a endomycorrhiza for phosphorus absorption.

144. 'Himgiri' developed by hybridisation and selection for disease resistance against rust pathogens is a variety of

(1) Wheat
(2) Chilli
(3) Maize
(4) Sugarcane

Sol. Answer (1)

This variety is resistant against leaf and stripe rust, hill bunt.

145. Which of the followings is mainly produced by the activity of anaerobic bacteria on sewage?

(1) Marsh gas
(2) Laughing gas
(3) Propane
(4) Mustard gas

Sol. Answer (1)

It is by the activity of methanogens.

146. Agarose extracted from sea weeds finds use in

(1) Gel electrophoresis
(2) Spectrophotometry
(3) Tissue culture
(4) PCR

Sol. Answer (1)

Agarose extracted from sea weeds finds use in gel electrophoresis.

147. Maximum number of existing transgenic animals is of

(1) Pig
(2) Fish
(3) Mice
(4) Cow

Sol. Answer (3)

95% of the existing transgenic animals are mice.

148. Continuous addition of sugars in 'fed batch' fermentation is done to

(1) Degrade sewage
(2) Produce methane
(3) Obtain antibiotics
(4) Purify enzymes

Sol. Answer (4)

Continuous addition of sugar in fed 'batch' fermentation is done to purify enzymes.

149. The process of RNA interference has been used in the development of plants resistant to

(1) Insects (2) Nematodes

(3) Fungi (4) Viruses

Sol. Answer (2)

RNAi *i.e.,* RNA interference is used in the development of plants resistant to nematode like *Meloidegyne incognita*.

150. "Jaya" and "Ratna" developed for green revolution in India are the varieties of

(1) Bajra (2) Maize

(3) Rice (4) Wheat

Sol. Answer (3)

Jaya and Ratna are released throughout the rice growing belts of India.

151. Which one of the following organisms is not an example of eukaryotic cells

(1) *Amoeba proteus* (2) *Paramecium caudatum*

(3) *Escherichia coli* (4) Euglena *viridis*

Sol. Answer (3)

E. coli is a prokaryotic bacterium.

152. Which one of the following animals is correctly matched with its particular named taxonomic category?

(1) Housefly - *Musca*, an order (2) Tiger - *Tigris*, the species

(3) Cuttlefish - Mollusca, a class (4) Humans - Primata, the family

Sol. Answer (2)

The zoological name of tiger is *Panthera tigris* in which *Panthera* is genus and *tigris* is species.

153. In which one of the following the genus name, its two characters and its class/phylum are correctly matched?

	Genus name	Two characters		Class/ Phylum
(1)	*Aurelia*	(a)	cnidoblasts	Coelenterata
		(b)	Organ level of organization	
(2)	*Ascaris*	(a)	Body segmented	Annelida
		(b)	Males and females distinct	
(3)	*Salamandra*	(a)	A tympanum represents ear	Amphibia
		(b)	Fertilization is external	
(4)	*Pteropus*	(a)	Skin possesses hair	Mammalia
		(b)	Oviparous	

Sol. Answer (3)

Salamandra is a tailed amphibian, has tymphanum which represents ear.

154. Which one of the following groups of animals is correctly matched with its one characteristic feature without even a single exception?

(1) *Mammalia* : give birth to young ones

(2) *Reptilia* : possess 3-chambered heart with one incompletely divided ventricle

(3) *Chordata* : possess a mouth provided with an upper and a lower jaw

(4) *Chondrichthyes* : possess cartilaginous endoskeleton

Sol. Answer (4)

All chondrichthyes possess cartilaginous endoskeleton without exception.

155. What will you look for to identify the sex of the following?

(1) Male shark - Claspers borne on pelvic fins

(2) Female *Ascaris* - Sharply curved posterior end

(3) Male frog - A copulatory pad on the first digit of the hind limb

(4) Female cockroach - Anal cerci

Sol. Answer (1)

In class chondrichthyes males possess claspers on the pelvic fins.

156.

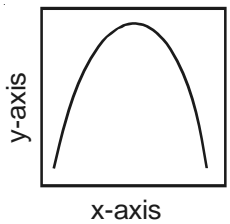

The curve given below show enzymatic activity with relation to three conditions (pH, temperature and substrate concentration)

What do the two axises(x and y) represent?

	x-axis	**y-axis**
(1)	Enzymatic activity	Temeperature
(2)	Enzymatic activity	pH
(3)	Temperature	Enzyme Activity
(4)	Substrate concentration	Enzymatic Activity

Sol. Answer (3)

X-axis represent temperature and Y-axis represent enzyme activity. All enzymes act at an optimum temperature, above and below this temperature the enzyme activity declines.

157. The ciliated columnar epithelial cells in humans are known to occur in

(1) Fallopian tubes and urethra

(2) Eustachian tube and stomach lining

(3) Bronchioles and Fallopian tubes

(4) Bile duct and oesophagus

Sol. Answer (3)

Ciliated columnar epithelium lines bronchioles and fallopian tubes.

158. Select the correct option with respect to mitosis

(1) Chromosomes move to the spindle equator and get alingned along equatorial plate in metaphase

(2) Chromatids separate but remain in the centre of the cell in anaphase

(3) Chromatids start moving towards opposite poles in telophase

(4) Golgi complex and endoplasmic reticulum are still visible at the end of prophase

Sol. Answer (1)

Chromatids show poleward movement in anaphase; golgi and ER disappears in late prophase.

159.

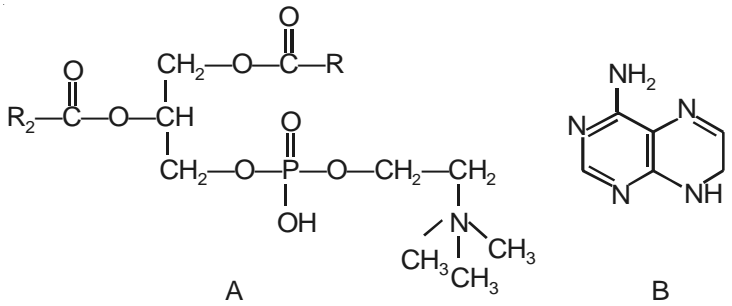

Which one of the following structural formulae of two organic compounds is **correctly** identified along with its related function?

(1) A : Lecithin - a component of cell membrane

(2) B : Adenine - a nucleotide that makes up nucleic acids

(3) A : Triglyceride - major source of energy

(4) B : Uracil - a component of DNA

Sol. Answer (1)

A is the formula of Lecithin. Lecithin is a phospholipid and is the component of the cell membranes. B is the formula of adenine which is a nitrogenous base not a nucleotide.

160. What was the most significant trend in the evolution of modern man (*Homo sapiens*) from his ancestors?

(1) Increasing brain capacity

(2) Upright posture

(3) Shortening of jaws

(4) Binocular vision

Sol. Answer (1)

The most significant trend in the evolution of modern man (*Homo sapiens*) from the ancestors is increasing brain capacity.

161. Which one of the following conditions correctly describes the manner of determining the sex in the given example?

(1) Homozygous sex chromosomes (XX) produce make in *Drosophila*

(2) Homozygous sex chromosomes (ZZ) determine female sex in birds

(3) XO type of sex chromosomes determine male sex in grasshopper

(4) XO condition in humans as found in Turner Syndrome, determines female sex

Sol. Answer (3)

X/A ratio determines sex in *Drosophila*; ♀ is heterogametic (ZW) in birds. In 'XO type' the 'O' determines maleness.

162. A person with unknown blood group under ABO system, has suffered much blood loss in an accident and needs immediate blood transfusion. His one friend who has a valid certificate of his own blood type, offers for blood donation without delay. What would have been the type of blood group of the donor friend?

(1) Type A
(2) Type B
(3) Type AB
(4) Type O

Sol. Answer (4)

The person with blood group O is said to universal donor, because in this, there are no antigens on the surface of RBC.

163. What are those structures that appear as 'beads-on-string' in the chromosomes when viewed under electron microscope?

(1) Base pairs
(2) Genes
(3) Nucleotides
(4) Nucleosomes

Sol. Answer (4)

Nucleosome consist of octameric histone core wrapped by dsDNA.

164. Match the source gland with its respective hormone as well as the function

	Source gland	Hormone	Function
(1)	Thyroid	Thyroxine	Regulates blood calcium level
(2)	Anterior pituitary	Oxytocin	Contraction of uterus muscles during child birth
(3)	Posterior pituitary	Vasopressin	Stimulates resorption of water in the distal tubules in the nephron
(4)	Corpus luteum	Estrogen	Supports pregnancy

Sol. Answer (3)

Vasopressin (ADH) is synthesised in hypothalamus but released into the blood from posterior lobe of pituitary, so it is called as a hormone of posterior lobe. It stimulates reabsorption of water in distal tubules in the nephron.

165. Which of the following is **correctly** stated as happens in the common cockroach?

(1) The food is ground by mandibles an gizzard
(2) Malpighian tubules are excretory organ projecting out from the colon
(3) Oxygen is transported by haemoglobin blood
(4) Nitrogenous excretory product is urea

Sol. Answer (1)

In cockroach the food is grinded by mandibles and gizzard. In insects there is no oxygen transporting pigment and nitrogenous excretory product is uric acid.

166. A large proportion of oxygen is left unused the human blood even after its uptake by the body tissues. This O_2

(1) Helps in releasing more O_2 to the epithelium tissues
(2) Acts as a reserve during muscular exercise
(3) Raises the pCO_2 of blood to 75 mm of Hg
(4) Is enough to keep oxyhaemoglobin saturation at 96%

Sol. Answer (2)

Our tissues are able to utilise only 25% of O_2 carried by arterial blood. Our venous blood is still 75% saturated with O_2. This O_2 acts as a reserve during muscular exercise.

167. Which one of the following enzymes carries on the initial step in the digestion of milk in humans?

(1) Trypsin (2) Pepsin

(3) Rennin (4) Lipase

Sol. Answer (2)

In humans milk protein digesting enzyme in stomach is pepsin. In calves it is rennin. Rennin is also present in small amounts in human infants but not adults. Pepsin acts on water soluble caseinogen (milk protein) to form solubles 'casein'. This combines with calcium salts to form insoluble calcium paracaseinate, which gets readily digested enzymatically.

168. Which one of the following is not a part of a renal pyramid?

(1) Loops of Henle (2) Peritubular capillaries

(3) Convoluted tubules (4) Collecting ducts

Sol. Answer (3)

In Bowman's capsule PCT and DCT are in renal cortex, whereas, loops of Henle are in medullary pyramids.

169. One very special feature in the earthworm *pheretima* is that

(1) It has a long dorsal tubular heart

(2) Fertilisation of eggs occurs inside the body

(3) The typhlosole greatly increases the effective absorption area of the digested food in the intestine

(4) The S-shaped setae embedded in the integument are the defensive weapons used against the enemies

Sol. Answer (3)

In earthworm, mid dorsal villi typhlosole greatly increases the effective absorption area of the digested food in the intestine.

170. Two friends are eating together on a dining table. One of them suddenly starts coughing while swallowing some food. This coughing would have been due to improper movement of

(1) Tongue (2) Epiglottis

(3) Diaphragm (4) Neck

Sol. Answer (2)

If a person suddenly starts coughing while swallowing food, it is due to improper movement of epiglottis. If the glottis is not properly closed some food can enter respiratory tract.

171. Arteries are best defined as the vessels which

(1) Carry blood from one visceral organ to another visceral organ

(2) Supply oxygenated blood to the different organs

(3) Carry blood away from the heart to different organs

(4) Break up into capillaries which reunite to form a vein

Sol. Answer (3)

Arteries are best defined as vessels which carry blood away from the heart to different organs.

172. 'Bundle of His' is a part of which one of the following organs in humans?

(1) Pancreas (2) Brain

(3) Heart (4) Kidney

Sol. Answer (3)

'Bundle of His' is a part of conducting system of human heart.

173. The purplish red pigment rhodopsin contained in the rods type of photoreceptor cells of the human eye, is a derivative of

(1) Vitamin A (2) Vitamin B_1

(3) Vitamin C (4) Vitamin D

Sol. Answer (1)

Vitamin A is the precursor of the purplish red pigment rhodopsin contained in the rods (photoreceptor) cells of human eye.

174. Which one of the following plasma proteins is involved in the coagulation of blood?

(1) Fibrinogen
(2) An albumin
(3) Serum amylase
(4) A globulin

Sol. Answer (1)
Fibrinogen is a plasma protein involved in clotting of blood.

175. When a neuron is in resting state i.e. not conducting any impulse, the axonal membrane is

(1) Comparatively more permeable to K^+ ions and nearly impermeable to Na^+ ions

(2) Comparatively more permeable to Na^+ ions and nearly impermeable to K^+ ions

(3) Equally permeable to both Na^+ and K^+ ions

(4) Impermeable to both Na^+ and K^+ ions

Sol. Answer (1)
When a neuron is in resting state *i.e.,* not conducting any impulse, the axonal membrane is comparatively more permeable to K^+ ions and nearly impermeable to Na^+ ions.

176. Which one of following **correctly** explains the function of a specific part of a human nephron?

(1) Afferent arteriole : Carries the blood away from the glomerulus towards renal vein

(2) Podocytes : Create minute spaces (slit pores) for the filtration of blood into the Bowman's capsule

(3) Henle's loop : Most reabsorption of the major substances from the glomerular filtrate

(4) Distal convoluted tubule: Reabsorption of K^+ ions into the surrounding blood capillaries

Sol. Answer (2)
Podocytes are specialised squamous epithelial cells in the inner wall of Bowman's capsule. They give rise to foot like processes which form filtration slits for the filtration of blood into the Bowman's capsule.

177. Given below is an incomplete table about certain hormones, their source glands and one major effect of each on the body in humans. Identify the correct option for the three blanks A, B and C

GLANDS	SECRETION	EFFECT ON BODY
A	Oestrogen	Maintenance of secondary sexual characters
Alpha cells of Islets of Langerhans	B	Raises blood sugar level
Anterior pituitary	C	Over secretion leads to gigantism

Options

	A	B	C
(1)	Placenta	Glucagon	Calcitonin
(2)	Ovary	Glucagon	Growth hormone
(3)	Placenta	Insulin	Vasopressin
(4)	Ovary	Insulin	Calcitonin

Sol. Answer (2)

A. Ovary secretes oestrogen for maintenance of secondary sexual characters.

B. Alpha cells of Islets of Langerhans secrete glucagon which raises blood sugar level.

C. Anterior lobe of pituitary secretes growth hormone. Its over secretion leads to gigantism.

178. Uricotelic mode of passing out nitrogenous wastes in found in

(1) Insects and Amphibians
(2) Reptiles and Birds
(3) Birds and Annelids
(4) Amphibians and Reptiles

Sol. Answer (2)

Reptiles and birds are uricotelic.

179.

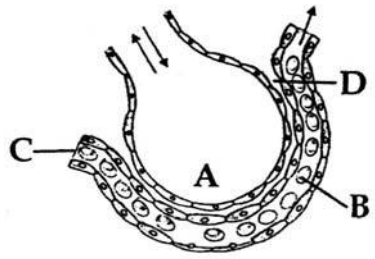

The figure given below shows a small part of human lung where exchange of gases takes place. In which one of the options given below, the one part **A**, **B**, **C** or **D** is **correctly** identified along with its function?

Options

(1) **B :** Red blood cell - transport of CO_2 mainly

(2) **C :** Arterial capillary - passes oxygen to tissues

(3) **A :** alveolar cavity - main site of exchange of respiratory gases

(4) **D :** Capillary wall - exchange of O_2 and CO_2 takes place here

Sol. Answer (3)

A is the alveolar cavity which is the main site of exchange of respiratory gases.

180. Which one of the following statements is correct regarding blood pressure?

(1) 190/110 mmHg may harm vital organs like brain and kidney

(2) 130/90 mmHg is considered high and requires treatment

(3) 100/55 mmHg is considered an ideal blood pressure

(4) 105/50 mmHg makes one very active

Sol. Answer (1)

Hypertension occurs if the blood pressure is 190/110. This can harm the vital organs like brain and kidneys.

181. Which one of the following statements is **correct** with respect to kidney function regulation?

(1) During summer when body loses lot of water by evaporation, the release of ADH is suppressed

(2) When someone drinks lot of water, ADH release is suppressed

(3) Exposure to cold temperature stimulates ADH release

(4) An increase in glomerular blood flow stimulates formation of Angiotensin II

Sol. Answer (2)

When someone drinks lot of water which is not required by his body, the osmolarity of the blood will decrease. The decrease in osmolarity will inhibit the release of ADH. ADH not released DCT becomes less permeable to water, and excess of water is eliminated.

182.

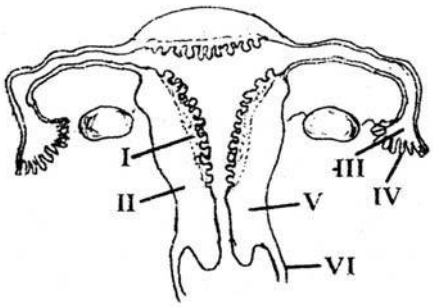

The figure given below depicts a diagrammatic sectional view of the female reproductive system of humans. Which one set of three parts out of I – VI have been **correctly** identified?

(1) (I) Perimetrium, (II) Myometrium, (III) Fallopian tube

(2) (II) Endometrium, (III) Infundibulum, (IV) Fimbriae

(3) (III) Infundibulum, (IV) Fimbriae, (V) Cervix

(4) (IV) Oviducal funnel, (V) Uterus, (VI) Cervix

Sol. Answer (3)

III is infundibulum

IV is fimbriae

V is cervix

183. The testes in humans are situated outside the abdominal cavity inside a pouch called scrotum. The purpose served is for

(1) Providing a secondary sexual feature for exhibiting the male sex

(2) Maintaining the scrotal temperature lower than the internal body temperature

(3) Escaping any possible compression by the visceral organs

(4) Providing more space for the growth of epididymis

Sol. Answer (2)

The tests in humans are situated outside the abdominal cavity in scrotal sacs. This is because the temperature of scrotal sacs is 2.5°C lesser than internal body temperature.

184. Which one of the following is the most widely accepted method of contraception in India, as at present?

(1) IUDs' (Intra uterine devices) (2) Cervical caps

(3) Tubectomy (4) Diaphragms

Sol. Answer (1)

The most widely accepted method of contraception in India is IUDs.

185. If for some reason, the vasa efferentia in the human reproductive system get blocked, the gametes will not be transported from

(1) Vagina to uterus (2) Testes to epididymis

(3) Epididymis to vas deferens (4) Ovary to uterus

Sol. Answer (2)

The path of transport of gametes is Seminiferous tubules $\rightarrow$ rete testis $\rightarrow$ vasa efferentia $\rightarrow$ epididymis. So, if vasa efferentia are blocked the gametes from testes will not enter epididymis.

186. Medical Termination of Pregnancy (MTP) is considered safe up to how many weeks of pregnancy?

(1) Six weeks
(2) Eight weeks
(3) Twelve weeks
(4) Eighteen weeks

Sol. Answer (3)

MTPs are considered safe upto twelve weeks of pregnancy.

187. Which one of the following is categorised as a parasite in **true sense**?

(1) The cuckoo (koel) lays its egg in crow's nest

(2) The female Anopheles bites and sucks blood from humans

(3) Human foetus developing inside the uterus draws nourishment from the mother

(4) Head louse living on the human scalp as well as laying eggs on human hair

Sol. Answer (4)

Head louse living on the human scalp as well as laying eggs on human hair is a parasite in true sense. Female mosquito is not considered as a parasite, though it needs human blood for reproduction. Koel that lays in crow's nest is just a brood parasite.

188.

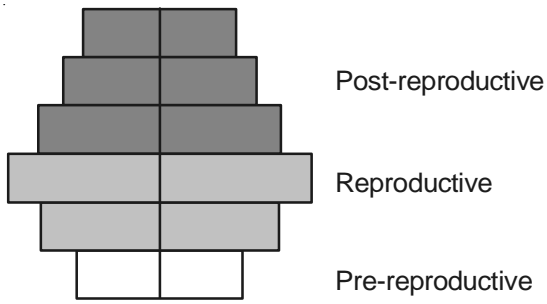

What type of human population is represented by the following pyramid?

(1) Expanding population
(2) Vanishing population
(3) Stable population
(4) Declining population

Sol. Answer (4)

It is an Urn shaped pyramid with least number of pre-reproductive individuals.

189. Which one of the following statements for pyramid of energy is **incorrect**, whereas the remaining three are correct?

(1) It is upright in shape

(2) Its base is broad

(3) It shows energy content of different trophic level organisms

(4) It is inverted in shape

Sol. Answer (4)

It is never inverted.

190. Ethanol is commercially produced through a particular species of

(1) *Aspergillus*
(2) *Saccharomyces*
(3) *Clostridium*
(4) *Trichoderma*

Sol. Answer (2)

Yeast species.

191. Consider the following four conditions (a - d) and select the correct pair of them as adaptation to environment in *desert lizards*.

The conditions

(a) Burrowing in soil to escape high temperature

(b) Losing heat rapidly from the body during high temperature

(c) Bask in sun when temperature is low

(d) Insulating body due to thick fatty dermis

(1) (a), (b) (2) (c), (d)

(3) (a), (c) (4) (b), (d)

Sol. Answer (3)

The adaptations in desert lizard are

(i) burrowing in soil to escape high temperature

(ii) bask in sun when temperature is low

192. Which one of the following pairs of gases are the major cause of "Greenhouse Effect"?

(1) CO_2 and N_2O (2) CO_2 and O_3

(3) CO_2 and CO (4) CFCs and SO_2

Sol. Answer (1)

CO_2, CH_4, N_2O and CFC are common green house gases.

193. Where will you look for the sporozoites of the malarial parasite?

(1) Salivary glands of freshly moulted female *Anopheles* mosquito

(2) Saliva of infected female *Anopheles* mosquito

(3) Red blood corpuscles of humans suffering from malaria

(4) Spleen of infected humans

Sol. Answer (2)

Sporozoites are the infective stage of malarial parasite. They present in the saliva of infected female *Anopheles* mosquito.

194. When two unrelated individuals or lines are corssed, the performance of F1 hybrid is often superior to both its parents. This phenomenon is called

(1) Metamorphosis (2) Heterosis

(3) Transformation (4) Spheing

Sol. Answer (2)

Heterosis is equivalent to hybrid vigour.

195. A certain patient is suspected to be suffering from Acquired Immuno Deficiency Syndrome. Which diagnostic technique will you recommend for its detection?

(1) WIDAL (2) ELISA

(3) MRI (4) Ultra sound

Sol. Answer (2)

ELISA is a diagnostic test for AIDS.

196. At which stage of HIV infection does one usually show symptoms of AIDS?

(1) Within 15 days of sexual contact with an infected person

(2) When the infecting retrovirus enters host cells

(3) When viral DNA is produced by reverse transcriptase

(4) When HIV replicates rapidly in helper T-lymphocytes and damages large number of these

Sol. Answer (4)

Symptoms of AIDs appear when there is depletion of helper T-cells.

197. Given below is a sample of a portion of DNA strand giving the base sequence on the opposite strands. What is so special shown in it?

5′ _____ GAATTC _____ 3′

3′ _____CTTAAG _____ 5′

(1) Palindromic sequence of base pairs

(2) Replication completed

(3) Deletion mutation

(4) Start codon at the 5′ end

Sol. Answer (1)

5′ — GAATTC — 3′

3′ — CTTAAG — 5′

is the palindromic sequence, recognised by EcoRI.

198. The most common substrate used in distilleries for the production of ethanol is

(1) Molasses

(2) Corn meal

(3) Soya meal

(4) Ground gram

Sol. Answer (1)

Molasses are used commonly in distilleries for ethanol production

199. An organism used as biofertilizer for raising soyabean crop is

(1) *Nostoc*

(2) *Azotobacter*

(3) *Azospirillum*

(4) *Rhizobium*

Sol. Answer (4)

Soyabean is a legume associated symbiotically with *Rhizobium*.

200. There is a restriction endonuclease called *Eco*RI. What does "*co*" part in it stand for?

(1) coli

(2) colon

(3) coelom

(4) coenzyme

Sol. Answer (1)

In EcoRI, 'co' stands for coli (species of bacteria, from where it is obtained)